Year group: 3 Date:			
	Challenge 1	**Challenge 2**	**Challenge 3**
English	Watch the video on 'The Bare Necessities' from 30 sec to 1 minute 10 seconds and then write a recount. https://www.bing.com/videos/search?q=the+jungle+book&adlt=strict&view=detail&mid=7D9B19259C7F0D7355867D9B19259C7F0D735586&&FORM=VRDGAR&ru=%2Fvideos%2Fsearch%3Fq%3Dthe%2Bjungle%2Bbook%26FORM%3DHDRSC4%26adlt%3Dstrict Remember to include: 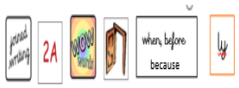 	Re watch the video on 'The Bare Necessities' from the start to 1 min 20 sec and then draw a story map to create what happens next. https://www.bing.com/videos/search?q=the+jungle+book&adlt=strict&view=detail&mid=7D9B19259C7F0D7355867D9B19259C7F0D735586&&FORM=VRDGAR&ru=%2Fvideos%2Fsearch%3Fq%3Dthe%2Bjungle%2Bbook%26FORM%3DHDRSC4%26adlt%3Dstrict Try to include: sentence openers adjectives and verbs expanded noun phrase	Watch the video on 'The Bare Necessities' from the start to 1 min 20 sec and then draw a story map to create what happens next. https://www.bing.com/videos/search?q=the+jungle+book&adlt=strict&view=detail&mid=7D9B19259C7F0D7355867D9B19259C7F0D735586&&FORM=VRDGAR&ru=%2Fvideos%2Fsearch%3Fq%3Dthe%2Bjungle%2Bbook%26FORM%3DHDRSC4%26adlt%3Dstrict Try to include: sentence openers adjectives and verbs Range of sentences.
Maths	a) Can you add 2 digit numbers? b)TTrockstars	a) Can you complete the questions to divide by 4? b)TTrockstars	a) Can you complete the questions to divide by 8? b)TTrockstars
Reading/ Spellings	Can you identify the incorrect spellings and spell them correctly? Remember to use your spelling mat inside your yellow book to help you.	Can you identify the incorrect spellings and spell them correctly? Remember to use your spelling mat inside your yellow book to help you.	Can you identify the incorrect spellings and spell them correctly? Remember to use your spelling mat inside your yellow book to help you.
	Don't worry if you have finished your home links book. Why not have a look at the e books that have been added to this week's folder and get stuck into one of those.		
Other	PE – Let's get those funky moves going and copy Jump Start Johnny to 'Shake it off'. Once you've had a go, why not try and make up your own routine. https://www.jumpstartjonny.co.uk/home		

Year 1 & 2 Common Exception Words

This Spot the Mistake with Mr. Whoops pack will cover the words from this statutory spelling

Year 1			Year 2			
a	is	so	after	cold	hour	path
are	love	some	again	could	improve	people
ask	me	the	any	door	kind	plant
be	my	there	bath	even	last	poor
by	no	they	beautiful	every	many	pretty
come	of	to	because	everybody	mind	prove
do	once	today	behind	eye	money	should
friend	one	was	both	fast	most	steak
full	our	we	break	father	move	sugar
go	pull	were	busy	find	Mr	sure
has	push	where	child	floor	Mrs	told
he	put	you	children	gold	old	water
here	said	your	Christmas	grass	only	who
his	says		class	great	parents	whole
house	school		climb	half	pass	wild
I	she		clothes	hold	past	would

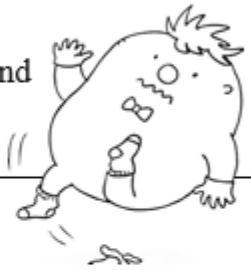

Challenge 1 spellings

Mr Whoops is a little bit clumsy…OK, OK, he's a lot clumsy! Even though he's really trying hard with his writing, he's still accidentally misspelt 12 of his Y1/Y2 common exception words. Can you spot his mistakes?

Highlight them in the passage of text.

Could you then correct the words at the bottom of the sheet and create a list for Mr. Whoops to practise?

Activity 3:

Th weather wus so beutifull tuday that my clas were allowed to stay outside for ower art lesson. We sat on the gras and looked at preety, colourful flowers. I had a plante that looked like it was made from gowld because the sun was shining on it. There were lots of wilde flowers in our school forest. I hope we do a lesson like that agen soon.

Mr. Whoops needs to practise these words:

_____ _____

_____ _____

_____ _____

_____ _____

_____ _____

_____ _____

Year 3 and 4 Common Exception Words

Aa
accident
accidentally
actual
actually
address
although
answer
appear
arrive
Bb
believe
bicycle
breath
breathe
build
busy
business
Cc
calendar
caught
centre
century
certain
circle
complete
consider
continue
Dd
decide
describe
different
difficult
disappear
Ee
early
earth
eight
eighth
enough
exercise
experience
extreme
Ff
famous
favourite
February
forward
forwards
fruit
Gg
grammar
group
guard
guide
Hh
heard
heart
height
history
Ii
imagine
increase
important
interest
island
Kk
knowledge
Ll
learn
length
library
Mm
material
medicine
mention
minute
Nn
natural
naughty
notice
Oo
occasion
occasionally
often
opposite
ordinary
Pp
particular
peculiar
perhaps
popular
position
possess
possession
possible
potatoes
pressure
probably
promise
purpose
Qq
quarter
question
Rr
recent
regular
reign
remember
Ss
sentence
separate
special
straight
strange
strength
suppose
surprise
Tt
therefore
though
thought
through
Vv
various
Ww
weight
woman
women

twinkl
visit twinkl.com

Challenge 2 and 3 spellings

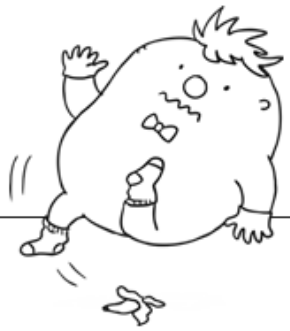

Mr Whoops is a little bit clumsy…OK, OK, he's a lot clumsy! Even though he's really trying hard with his writing, he's still accidentally misspelt twelve of his Y3/Y4 key spelling words. Can you spot his mistakes?

Highlight them in the passage of text.

Could you then correct the words at the bottom of the sheet and create a list for Mr. Whoops to practise?

Activity 3

My most treasured posession is a dinosaur bone fossil, which I found while I was walking throogh caves in Wales. I don't supposs it's every day that you stumble upon something almost 65 million years old! It must have been there since the days of eurly man. At first, I thought it was just some kind of stranje reflection from the water. I just couldn't beleave that such an inportant piece of hisstory was right there in front of my eyes! The dinosaur probobly died in the shallow water and then got buried in the mud. The wayght of the mud and the preasure of the water caused the fossil to be formed over thousands of years. I considur it to be a fantastic find!

Challenge 1 English help sheet

Spellings to help:

Spellings

Mowgli bananas

dancing jungle

leaves trees enjoying

ly words

carefully happily joyfully

slowly quickly curiously

Openers

Just then Suddenly

Next Today

At that moment

because

when

before

after

At that moment, ,Mowgli and Baloo were dancing happily around the leafy, bumpy ground before they decided what to do next.

Challenge 1 English – watch the video link up to 1 minute 10 seconds and then write a recount of the video using the help sheet to help you.

Try to include:

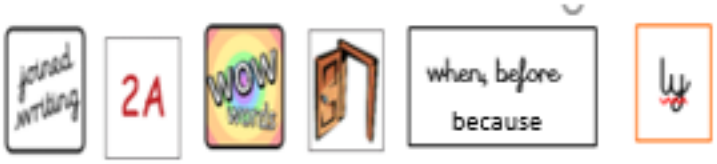

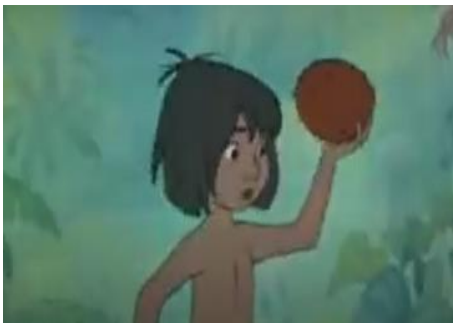

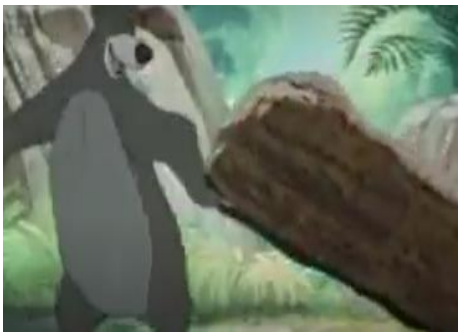

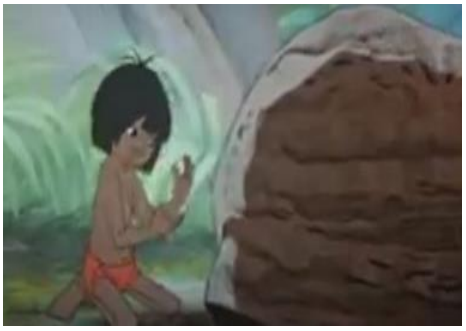

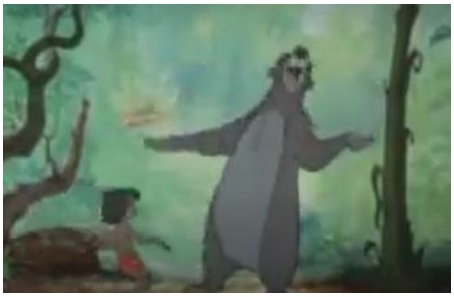

Challenge 2 and 3 English help sheet

Verbs

danced

jumped

stared

moved

leaped

dived

sneaked

wandered

stumbled

adjectives

glorious

magnificent

impressive

bustling

mammoth

fantastic

energetic

cheerful

excitable

nervous

bemused

Prepositions

behind

next to

underneath

below

next to

around

above

Sentence openers

One day

After a while

A moment later

Suddenly

Next

In the distance

Although

However

Nearby

Opposite

Conjunctions

If

since

as

when

although

while

after

because

unless

before

Challenge 1 Maths

Remember base 10

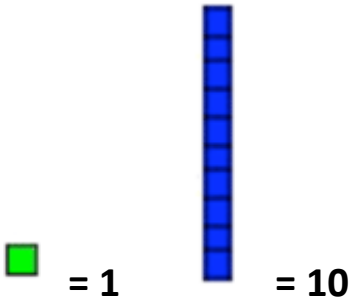

Add up the base 10 and write out the calculations.

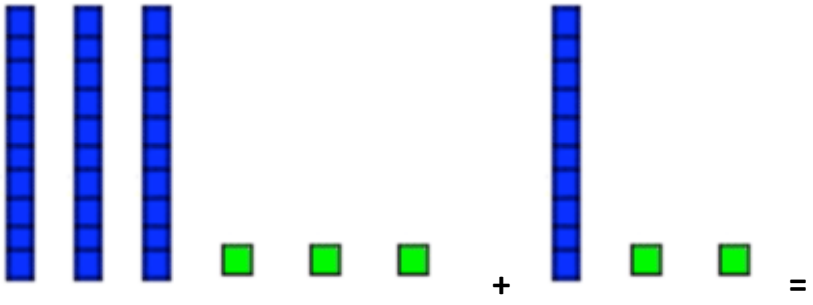

Draw base ten to work out these answers

a) 7 + 4

b) 10 + 30

c) 17 + 34

d) 19 + 21

e) 18 + 64

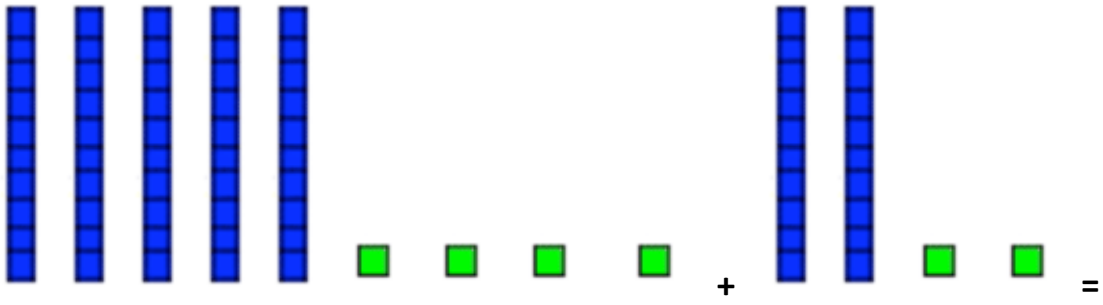

Add up the base 10 and write out the calculations.

Challenge 2 Maths

Divide by 4

1

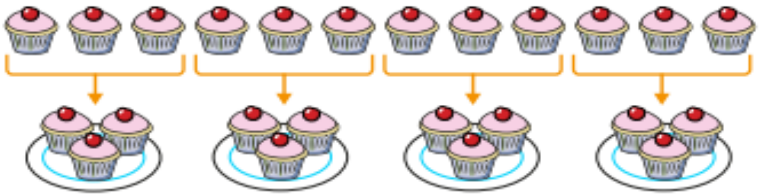

Here are 12 cakes.

Complete the sentences.

There are ☐ plates.

Each plate has ☐ cakes.

12 shared into ☐ equal groups is ☐

2

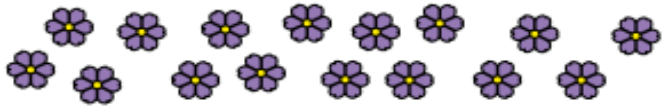

Circle groups of 4 flowers.

a) How many groups of 4 flowers did you make?

b) Complete the sentence.

There are ☐ groups of 4 in 16

3 Eva makes an array with 32 counters.

a) How many groups of 4 are in the array?

b) Use this to work out 32 ÷ 4

4 A farmer has 24 apples.

He wants to pack the apples equally into 4 bags.

How many apples will be in each bag?

5 There are 20 muffins.

4 muffins fit in 1 box.

Use a number line to work out how many boxes can be filled.

6

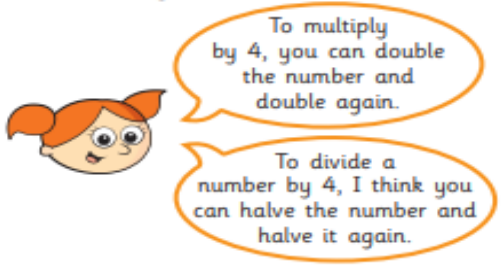

Alex is trying to divide 48 by 4

Use an array to show that Alex's method works.

Does Alex's method always work?

Challenge 2 task 2 Maths

If I had 69 pencils and split these into groups of 4. Would I be able to group these equally? Draw a number line to help.

Challenge 3 Maths

Divide by 8

1 Complete the sentences.

a)

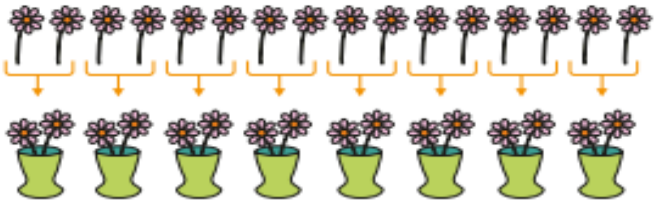

There are ☐ flowers.

There are ☐ vases.

Each vase has ☐ flowers.

16 shared into ☐ equal groups is ☐

b)

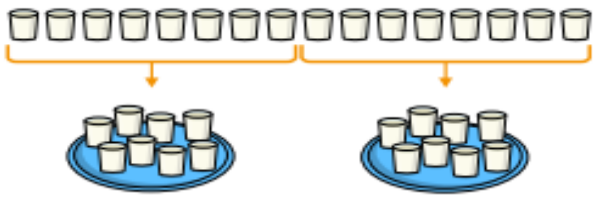

There are 16 glasses of milk.

There are ☐ glasses of milk on each tray.

There are ☐ trays.

16 shared into ☐ equal groups is ☐

2 Make an array using 40 counters.

Use the array to help you complete the divisions.

a) 40 ÷ 8 = ☐ b) 40 ÷ 5 = ☐

3 32 coins are shared between 8 people.

How many coins does each person get?

4 Complete the bar models and write a division statement for each.

a)

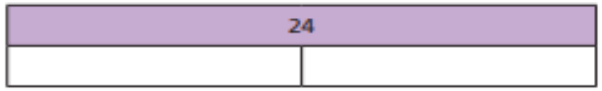

b)

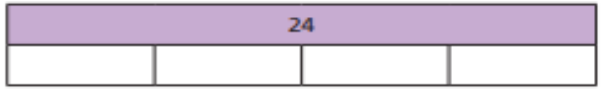

c)

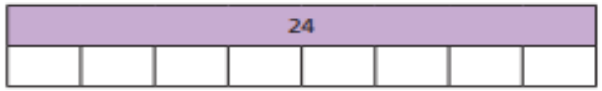

What do you notice?

5 40 kg of potatoes are packed into 8 kg bags.

How many 8 kg bags can be filled?

Challenge 3 Maths task 2

Which numbers divide by 8 exactly?

23	28	32	64	65

How did you work this out?