Year group: 3 Date:			
	Challenge 1	**Challenge 2**	**Challenge 3**
English	https://www.bing.com/videos/search?q=rumble+in+the+jungle+interactive+story&adlt=strict&view=detail&mid=363A28C6A3009D2C936C363A28C6A3009D2C936C&&FORM=VDRVRV Watch the video link from 1 minute 30 seconds to 2 minutes 45 seconds and then write a recount.	Use your story map or the glass house picture included to write the what happens next in the story. Look at the help sheet to see what to include.	Use your story map or the glass house picture included to write the what happens next in the story. Look at the help sheet to see what to include.
Maths	a) Can you complete the multiplication questions on x5. b)TTrockstars	a) Can you use the grid method to multiply by 8. Use the help sheet if your unsure. b)TTrockstars	a) Can you identify the multiplication question and then complete the calculation using the grid method and column addition. b)TTrockstars
Reading/	Can you identify the incorrect spellings and spell them correctly? Remember to use your spelling mat	Can you identify the incorrect spellings and spell them correctly? Remember to use	Can you identify the incorrect spellings and spell them correctly? Remember to

<table>
<tr><td rowspan="2">Spellings</td><td>inside your yellow book to help you.</td><td>your spelling mat inside your yellow book to help you.</td><td>use your spelling mat inside your yellow book to help you.</td></tr>
<tr><td colspan="3">Don’t worry if you have finished your home links book. Why not have a look at the e books that have been added to this week’s folder and get stuck into one of those.</td></tr>
<tr><td>Other</td><td colspan="3">Sports week day 3 – Let’s go for a walk and play Colour Master!

As you are walking, the Colour Master calls out a colour (blue, for example). Everyone then has to run and touch or find something blue. First one to touch or find an object of that colour becomes the Master. You can also play by elimination - continue until only one person remains.

Who will win?</td></tr>
</table>

Year 1 & 2 Common Exception Words

This Spot the Mistake with Mr. Whoops pack will cover the words from this statutory spelling

Year 1			Year 2			
a	is	so	after	cold	hour	path
are	love	some	again	could	improve	people
ask	me	the	any	door	kind	plant
be	my	there	bath	even	last	poor
by	no	they	beautiful	every	many	pretty
come	of	to	because	everybody	mind	prove
do	once	today	behind	eye	money	should
friend	one	was	both	fast	most	steak
full	our	we	break	father	move	sugar
go	pull	were	busy	find	Mr	sure
has	push	where	child	floor	Mrs	told
he	put	you	children	gold	old	water
here	said	your	Christmas	grass	only	who
his	says		class	great	parents	whole
house	school		climb	half	pass	wild
I	she		clothes	hold	past	would

Challenge 1 spellings

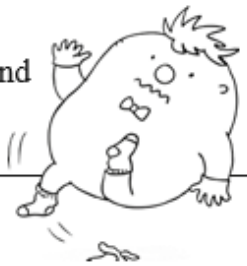

Mr Whoops is a little bit clumsy…OK, OK, he's a lot clumsy! Even though he's really trying hard with his writing, he's still accidentally misspelt 10 of his Y1/Y2 common exception words. Can you spot his mistakes?

Highlight them in the passage of text.

Could you then correct the words at the bottom of the sheet and create a list for Mr. Whoops to practise?

Activity 8:

We had new neighbours move in next dor. Thay popped over this morning to tell us wheer they used to live and why they had wanted to move heer (apparently, it iss a very nice area). The lady said she didn't think they'd ever finde such a nice house bye a park and with a garden pathe. I really liked them because they gave me some sweets, but mum said I wasn't allowed becus they had too much shuger in them.

Mr. Whoops needs to practise these words:

_____ _____

_____ _____

_____ _____

_____ _____

_____ _____

Year 3 and 4 Common Exception Words

Aa
accident
accidentally
actual
actually
address
although
answer
appear
arrive
Bb
believe
bicycle
breath
breathe
build
busy
business
Cc
calendar
caught
centre
century
certain
circle
complete
consider
continue
Dd
decide
describe
different
difficult
disappear
Ee
early
earth
eight
eighth
enough
exercise
experience
extreme
Ff
famous
favourite
February
forward
forwards
fruit
Gg
grammar
group
guard
guide
Hh
heard
heart
height
history
Ii
imagine
increase
important
interest
island
Kk
knowledge
Ll
learn
length
library
Mm
material
medicine
mention
minute
Nn
natural
naughty
notice
Oo
occasion
occasionally
often
opposite
ordinary
Pp
particular
peculiar
perhaps
popular
position
possess
possession
possible
potatoes
pressure
probably
promise
purpose
Qq
quarter
question
Rr
recent
regular
reign
remember
sentence
separate
special
straight
strange
strength
suppose
surprise
Tt
therefore
though
thought
through
Vv
various
Ww
weight
woman
women

twinkl
visit twinkl.com

Challenge 2 and 3 spellings

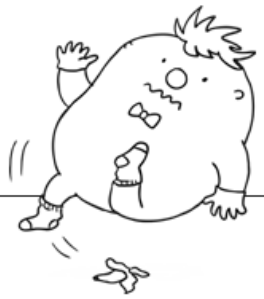

Mr Whoops is a little bit clumsy…OK, OK, he's a lot clumsy! Even though he's really trying hard with his writing, he's still accidentally misspelt twelve of his Y3/Y4 key spelling words. Can you spot his mistakes?

Highlight them in the passage of text.

Could you then correct the words at the bottom of the sheet and create a list for Mr. Whoops to practise?

Activity 8

Last year, I was lucky enough to visit a popuwler Caribbean iland. While I was there, I went on a tour of a local rainforest. All around me were trees filled with exotic frut and stunning wildlife. Our tour gyde was full of knowlege about the forest and there wasn't any qwestion that he couldn't anser. He talked at lenth about deforestation and how a qwurter of the trees had sadly already been cut down. This is a terrible shame as some plants found there are of great importance for making medcine which kept the island in buziness. If they continuw to destroy it, then I might not ever get to return to the fabulous place.

Mr. Whoops needs to practise these words: _____ _____ _____

Challenge 1 English help sheet

Spellings to help:

Spellings

Elephant giraffe
zebra flying
galloping running
trotting bird grass
clouds dazed drifting
falling

ly words

carefully happily joyfully
slowly quickly curiously

Openers

Just then Suddenly
Next Today
At that moment

because

when

before

after

At that moment, the bright, red bird came swooping down towards the elephant quickly because he was looking for some where to land.

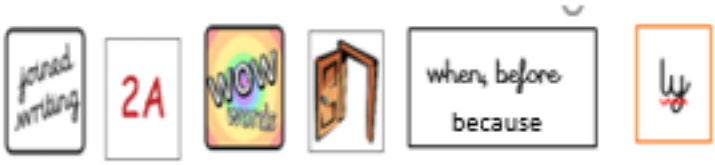

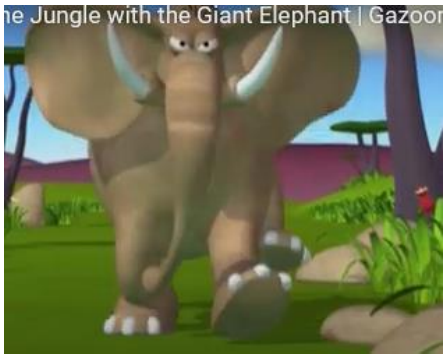

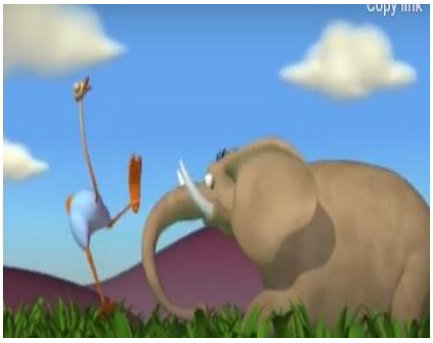

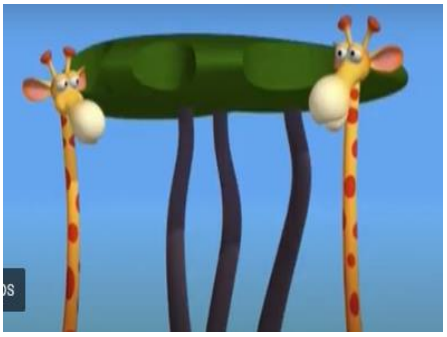

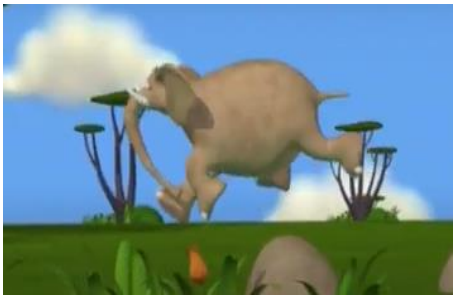

Challenge 1 English – watch the video link from 1 minute 30 seconds to 2 minutes 45 seconds and then write a recount of the video using the help sheet to help you.

Try to include:

Challenge 2 and 3 English help sheet page 1 of 2

Use this picture and your story map from yesterday to help you write what you think happens next.

Ch2

Can you include;

Sentence openers

Powerful verbs and adjectives

A range of conjunctions

(I SAW A WABUB)

Ch 3 -

Can you include;

A range of sentence types

Powerful verbs and adjectives

A range of conjunctions

prepositions

(I SAW A WABUB)

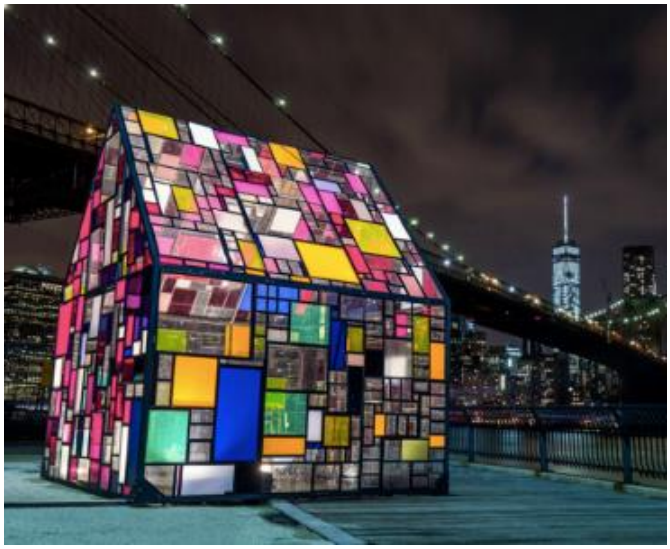

Curiously, I stood staring inside the enormous glass house shining brightly while I watched in amazement as each pane of glass reflected into the water.

Challenge 2 and 3 English help sheet page 2 of 2

Verbs

danced

jumped

stared

moved

leaped

dived

sneaked

wandered

stumbled

adjectives

glorious

magnificent

impressive

bustling

mammoth

fantastic

energetic

cheerful

excitable

nervous

bemused

Prepositions

behind

next to

underneath

below

next to

around

above

Sentence openers

One day

After a while

A moment later

Suddenly

Next

In the distance

Although

However

Nearby

Opposite

Conjunctions

If

since

as

when

although

while

after

because

unless

before

Challenge 1 Maths

a)

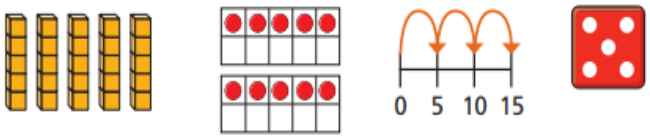

Match the picture to the times-table fact.

3 × 5 2 × 5 1 × 5 5 × 5

b) Draw a picture to show 4 × 5

a)

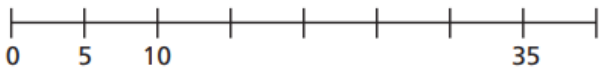

Complete the number line.

b) Which times-table does the number line show?

1 times-table 2 times-table 5 times-table

How do you know?

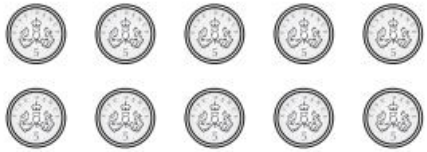

How much money does Ron have?

Complete the multiplication.

☐ × ☐ = ☐

Complete the number sentences.

a) 5 × 5 = ☐

b) ☐ = 9 × 5

c) 5 × 6 = ☐

d) 5 × ☐ = 40

e) 35 = ☐ × 5

f) ☐ = 11 × 5

g) 5 × ☐ = 5

h) 5 × 0 = ☐

i) 10 = 5 × ☐

j) ☐ × 5 = 60

Maths challenge 2 and 3 help sheet

Multiplying using the grid method

16 X 3

X	10	6
3	30	18

Step 1 Draw grid

Step 2 Partition

Step 3 Multiply

Step 4 Add together

3	0
1	8
4	8

Challenge 2 Maths

63 x 8 =

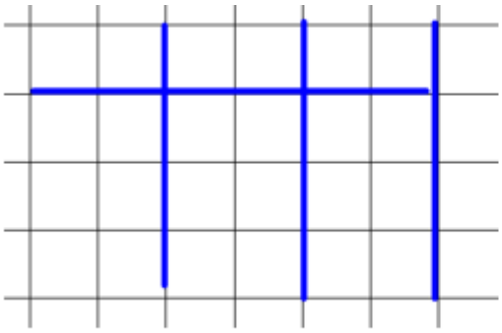

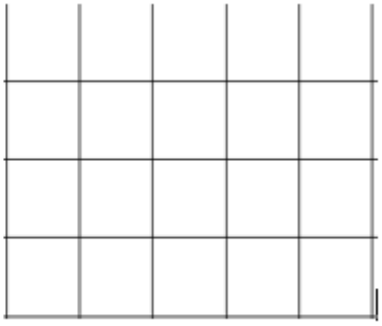

29 x 8 =

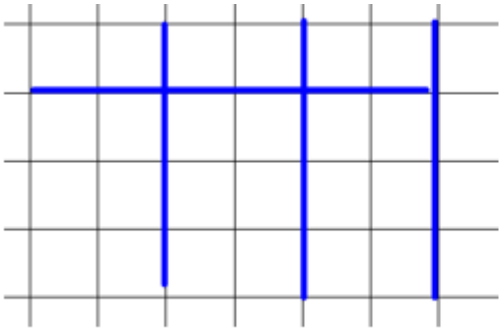

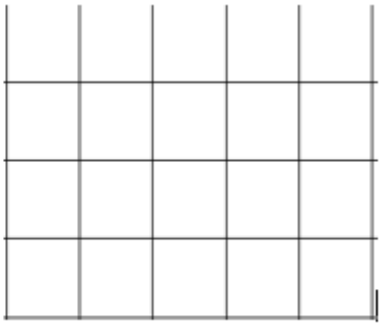

61 x 8 =

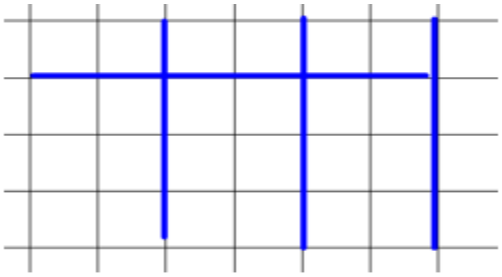

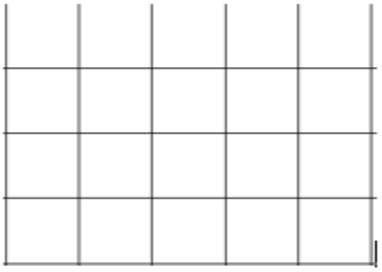

87 x 4 =

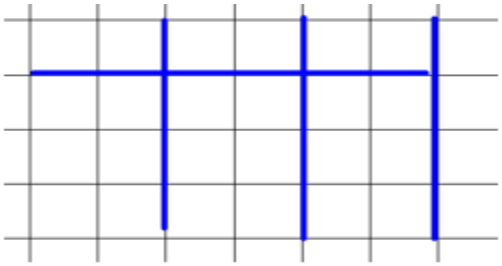

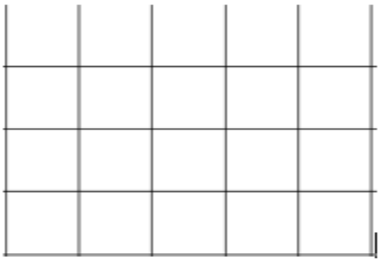

Challenge 2 task 2

Can you spot my mistake and correct it using the template below?

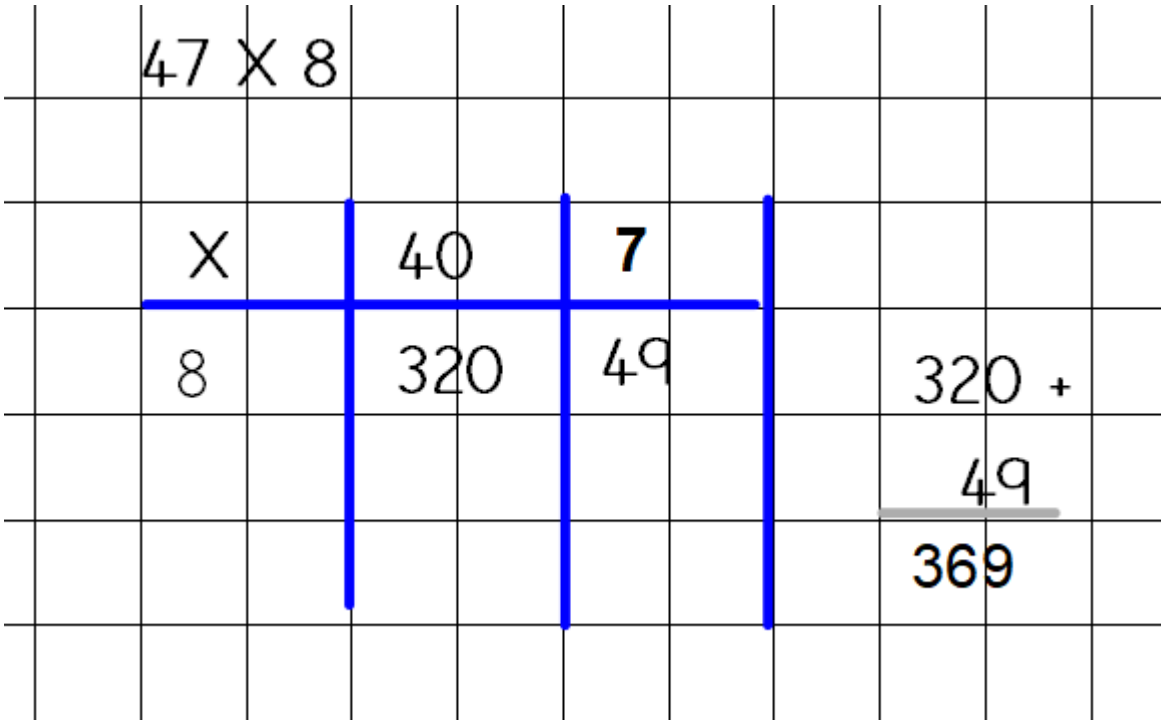

47 x 8 =

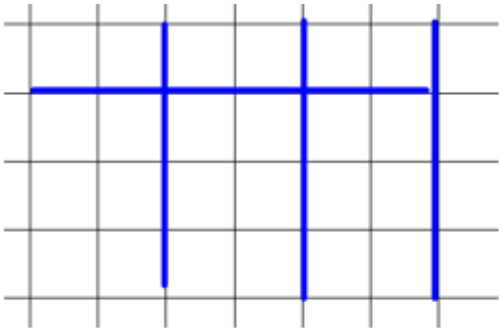

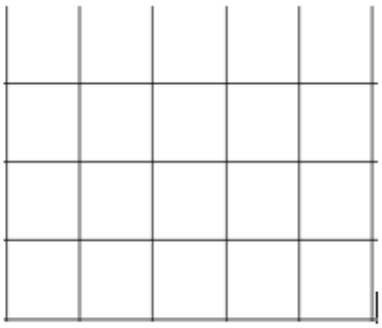

Challenge 3 Maths – read the question and highlight the key information. Write the multiplication in the grid.

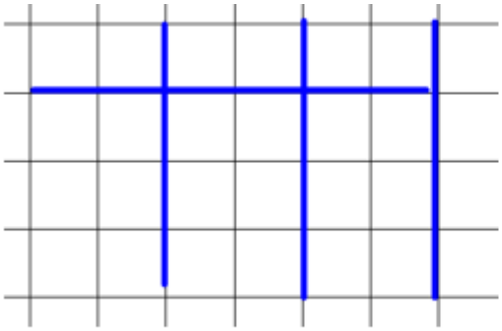

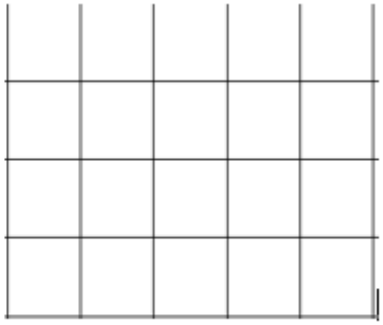

Sam has 6 packs of pencils. Each pack contains 24 pencils. How many pencils does Sam have altogether?

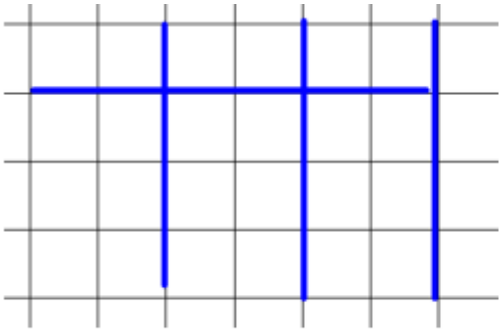

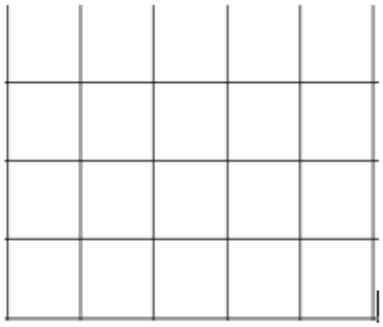

Jack and 7 friends each have £19 to spend on their day trip. How much money have they got between?

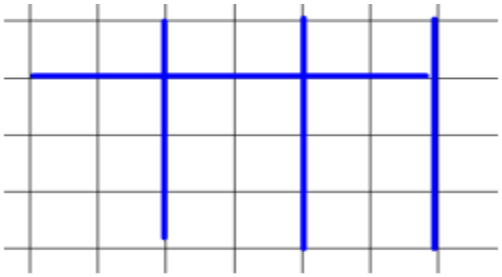

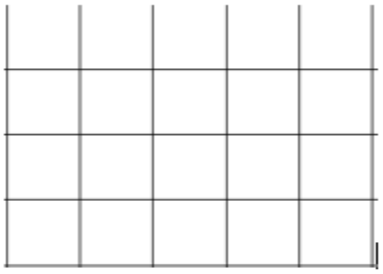

Ben, Tom, Sarah and Emily have collected 24 teddies each. How many teddies do they have altogether?

Challenge 3 Maths continued …..

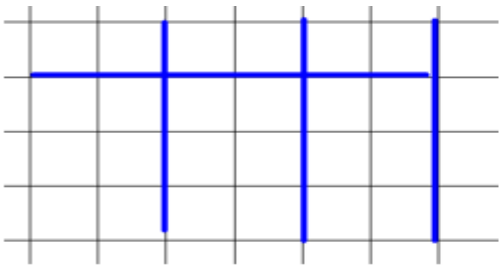

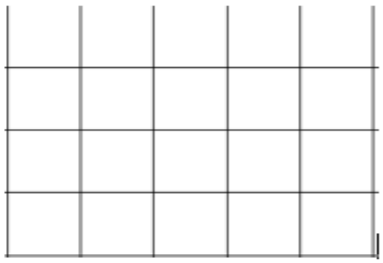

Andy, Jessica and 4 friends have enjoyed their day at the beach. They each collected 37 shells. How many shells do they have altogether?

Challenge 3 task 2

Can you spot my mistake and correct it using the template below?

Joe and 3 friends each had a pack of biscuits. Each pack of biscuits contained 32 biscuits. In total I counted 256 biscuits is this correct?

32 X 8

X	30	2
8	240	16

240 +
16
256