Year group: 3 Date:			
	Challenge 1	**Challenge 2**	**Challenge 3**
English	Can you draw a picture of a cow boy or cow girl and write adjectives for your picture?	Can you draw a picture of a cow boy or cow girl and write adjectives and verbs for your picture?	Can you draw a picture of a cow boy or cow girl and write adjectives, verbs and emotion words for your picture?
Maths	a) Can you find 10 more or 10 less? b)TTrockstars	a) Can you subtract the two 3-digit numbers using the column method crossing into the hundreds column? b)TTrockstars	a) Can you subtract the two 3-digit numbers using the column method crossing into the tens and hundreds column? b)TTrockstars
Reading/ Spellings	Can you find the common exception words in the word search?	Can you write out the common exception words and find them in the word search?	Can you write out the common exception words and find them in the word search?
	Don't worry if you have finished your home links book. Why not have a look at the e books that have been added to this week's folder and get stuck into one of those.		
Other	Geography – Watch the video about a map and compass. https://www.bbc.co.uk/bitesize/topics/zvsfr82/articles/zdk46v4 Now have a go at directing the pirate ship around the objects to get them to the treasure island e.g. south 2 spaces, east one space.		

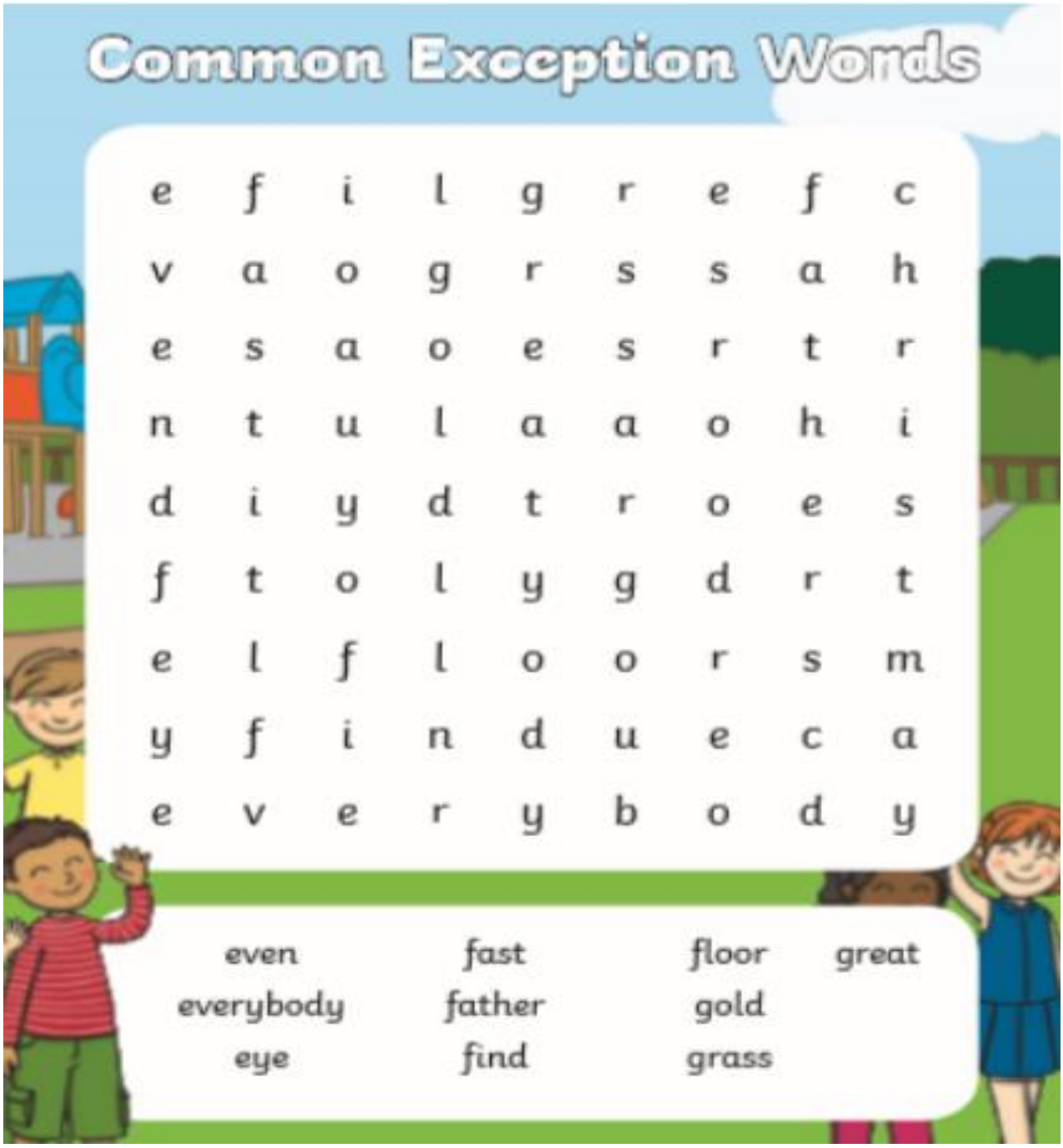

Challenge 1 spellings

Challenge 2 and 3 spellings

Spelling	Write	Write	Write
minute			
natural			
island			
perhaps			
remember			
special			
quarter			

Challenge 2 and 3 spellings continued

c	o	n	s	i	d	e	r	m	p	e	h
f	x	k	b	c	t	l	d	e	e	n	i
x	t	h	o	u	g	h	d	n	c	c	s
d	d	y	j	m	r	o	r	t	u	a	t
f	e	o	f	p	o	x	e	i	l	r	o
z	c	o	s	l	u	o	s	o	i	u	r
s	i	s	u	e	p	t	s	n	a	g	y
t	d	n	f	t	i	r	s	t	r	h	g
r	e	m	e	d	i	c	i	n	e	r	j
o	i	w	e	i	g	h	t	m	m	z	e
k	n	e	b	s	c	i	c	a	r	e	r
r	q	u	a	r	t	e	r	g	g	i	e

consider
mention
history
though
group

medicine
decide
weight
quarter
peculiar

Challenge 1 English

Draw your own picture of a cow boy or cow girl to write a set of adjectives (describing words) to describe the picture.

Write your adjectives in the boxes below.

Challenge 2 English - Draw your own picture of a cow boy or cow girl to write a set of adjectives (describing words) and a set of verbs (doing words) to describe the picture.

Write your adjectives in the boxes below.

Write your verbs in the boxes below.

Challenge 3 English - Draw your own picture of a cow boy or cow girl to write a set of adjectives, a set of verbs and a set of emotion words to describe the picture.

Add your adjectives into the boxes below.

Add your verbs into the boxes below.

Add your emotion words into the boxes below.

Challenge 1 Maths

10 more and 10 less

1

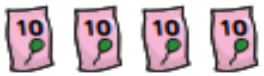

a) Dani has some balloons.

How many balloons does Dani have?

She buys one more bag of balloons.

How many balloons does Dani have now?

b)

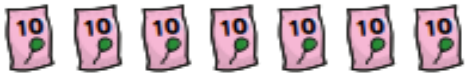

Mo has some balloons.

How many balloons does Mo have?

He gives one bag of balloons to his friend.

How many balloons does Mo have now?

2 Complete the tables.

a)

10 less	Number	10 more
	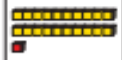	
	21	

b)

10 less	Number	10 more
	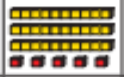	

c)

10 less	Number	10 more
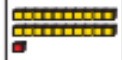		

3 Use a hundred square.

a) Circle the number 15

Colour in red the number that is 10 more than 15

Colour in blue the number that is 10 less than 15

b) Circle the number 43

Colour in red the number that is 10 more than 43

Colour in blue the number that is 10 less than 43

c) Circle the number 70

Colour in red the number that is 10 more than 70

Colour in blue the number that is 10 less than 70

d) What do you notice about your answers to part a), b) and c)?

4 Complete the sentences.

a) 10 more than 13 is ☐

b) 10 less than 81 is ☐

c) 10 more than ☐ is 60

d) 10 less than ☐ is 87

5 Is the statement true or false?

When finding 10 more or 10 less, the ones column doesn't change.

Challenge 2 Maths

Subtract this numbers together using column subtraction (remember to start with the ones column).

596 - 253

965 - 483

738 - 253

Challenge 2 task 2

True or false 652 – 371 =321 (show your workings below)

Challenge 3 Maths

Subtract this numbers together using column subtraction (remember to start with the ones column).

961 - 483

843 - 265

984 - 295

Challenge 3 task 2

True or false 875 – 796 =179 (show your workings below)

Other

Use the compass points to help you direct the pirate ship to the treasure island. You must avoid:

- deserted islands
- the shark
- the octopus

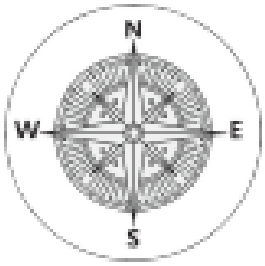

Start Here

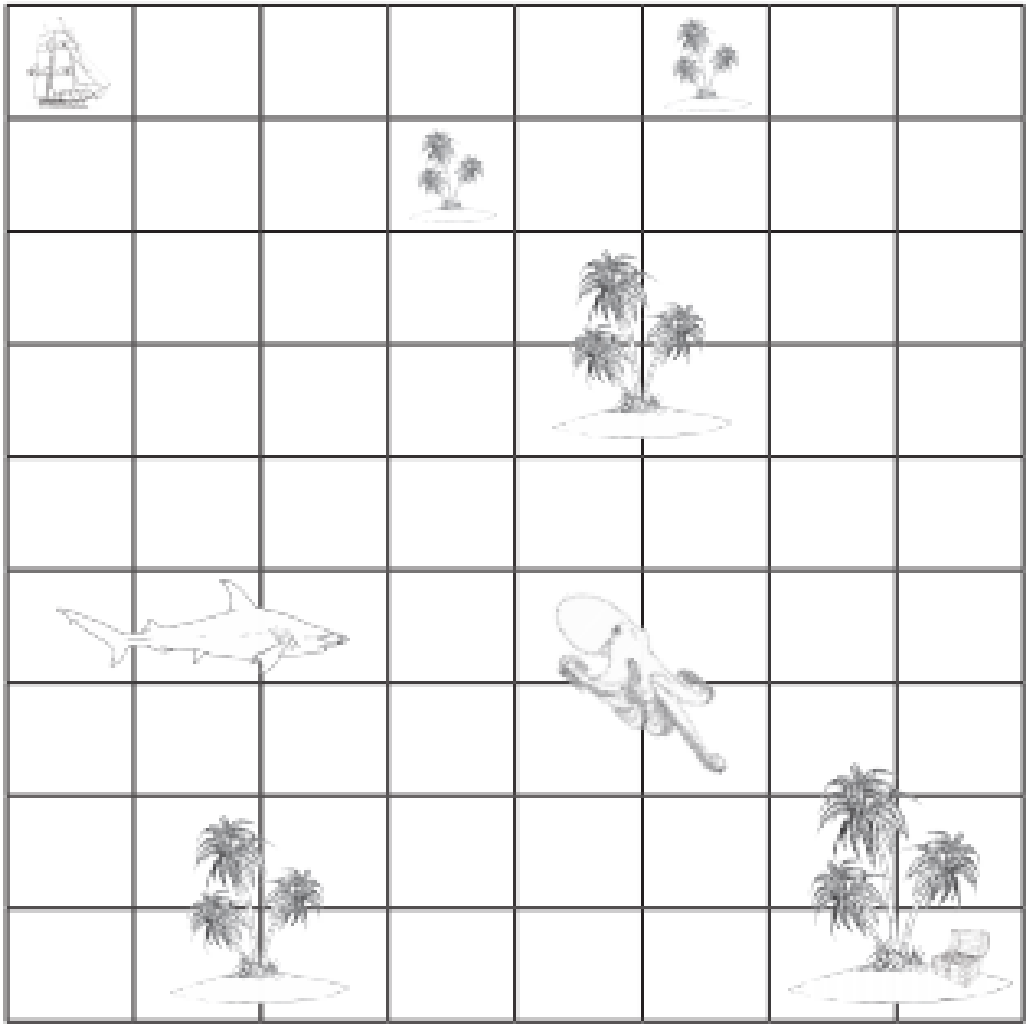