Year group: 3 Date:			
	Challenge 1	**Challenge 2**	**Challenge 3**
English	Can you write a book review of your favourite book you have during your time at home?	Can you write a book review of your favourite book you have during your time at home?	Can you write a book review of your favourite book you have during your time at home?
Maths	a) Can you add 2 digits and 1's? b)TTrockstars	a) Can you add the two 3-digit numbers using the column method crossing into the tens column? b)TTrockstars	a) Can you add the two 3-digit numbers using the column method crossing into the hundreds column? b)TTrockstars
Reading/ Spellings	Can you find the common exception words in the word search?	Can you find the common exception words in the word search?	Can you find the common exception words in the word search?
	Don't worry if you have finished your home links book. Why not have a look at the e books that have been added to this week's folder and get stuck into one of those.		
Other	Science - Let's learn about what plants need to grow. Go onto Education City and click on 'Science 15.6.20'. Watch the video first and then have a go at the activity. How much can you remember?		

Challenge 1 spellings

common exception words

O	E	E	Y	C	D	I	B	Z	P	Y	R	O	D	H
R	N	V	A	S	E	N	M	E	O	Z	O	G	Z	T
P	B	E	S	U	U	V	I	R	C	L	I	K	N	I
G	D	R	Q	L	Y	B	Y	M	X	A	S	A	E	W
X	X	Y	K	N	E	W	B	J	T	G	U	V	D	O
V	D	B	B	G	O	S	F	M	A	E	P	S	Z	O
Q	D	O	A	Z	E	M	E	Z	W	Q	L	I	E	T
J	I	D	Y	L	Z	N	J	P	Q	N	M	V	L	X
L	M	Y	Y	C	F	Z	G	U	T	S	E	E	J	V
F	U	O	F	G	E	D	Q	H	R	F	V	V	Z	X
Y	Z	D	N	L	W	W	E	B	W	A	Y	O	E	V
S	X	N	P	E	A	T	N	E	W	D	D	Y	R	X
H	G	O	Q	T	Y	M	I	F	W	V	H	N	R	J
C	E	C	E	Z	Q	B	Z	E	R	H	Q	M	E	P
P	L	R	H	J	N	N	W	R	T	P	J	A	Q	O

because	**knew**	**people**	**with**	**busy**	**mind**
water	**everybody**	**money**	**went**		

Challenge 2 and 3 spellings

common exception words

B	D	E	X	V	L	O	Y	K	Z	P	B	N	F	T	J	Z	J	M	P
F	E	E	V	L	C	K	S	G	L	F	Y	R	E	F	F	E	V	R	G
R	E	C	X	C	N	W	B	X	K	M	N	S	B	V	J	A	H	Z	H
A	A	X	A	I	O	E	E	A	M	D	F	P	R	T	Q	H	C	F	T
Y	C	D	E	U	O	Z	N	B	F	F	S	U	U	J	Z	D	V	N	Z
Z	C	C	N	R	S	S	S	O	B	D	C	F	A	S	D	X	P	J	N
Y	N	U	I	E	C	E	Z	O	U	R	Q	Y	R	N	O	L	X	S	W
Y	V	W	X	D	L	I	Q	P	C	G	Q	Q	Y	L	K	I	I	I	M
L	E	F	Q	N	E	A	S	N	V	U	H	K	S	J	Z	X	K	U	C
S	B	G	V	V	E	N	C	E	E	Y	Z	B	R	R	D	P	F	F	B
L	G	U	B	R	S	I	T	S	W	A	J	N	H	B	Q	S	T	T	S
R	E	W	S	N	A	H	T	T	W	E	H	C	H	S	N	F	P	Y	P
B	C	R	D	O	M	I	Y	B	G	S	K	J	S	J	X	W	E	C	P
D	T	T	T	P	O	X	S	D	S	L	J	T	T	G	I	Z	X	H	C
J	E	U	X	N	V	Z	E	T	C	L	Z	P	G	C	W	N	X	A	R
U	K	C	E	J	U	L	U	P	V	K	B	P	O	G	S	L	A	Y	T
N	N	Q	I	X	W	A	N	T	L	G	K	O	Y	G	J	G	N	U	Y
X	L	M	O	O	H	A	U	W	C	U	K	T	K	X	Y	L	O	B	X
R	C	F	N	O	J	Z	Y	S	M	F	S	A	Z	Q	U	A	J	S	D
G	Z	K	C	O	S	B	Y	C	H	T	R	X	A	I	C	D	T	Y	S

accident	**answer**	**because**	**build**	**calendar**	**enough**
exercise	**February**	**knowledge**	**question**		

Challenge 1 English

A book review by: _____

Author: _____

Title: _____

What was the story about?

Who were the characters?

What did you like about the book?

Draw your favourite picture from the book.

Your rating: __ / 10

Challenge 2 English

A Book Review by _____

Your star rating for this book

☆☆☆☆☆

Title: _____ Author: _____

Plot What happens? Are there any plot twists?
Did you find the plot interesting?

Characters Who are the main characters?
Who was your favourite character? Why?

Your opinion Did you like the book?
What was your favourite part? Why?

Recommend Would you recommend this book to a friend?
Why or why not?

Challenge 3 – can you write a review of your favourite book?

Book Review

What my book is about:

_____
_____
_____
_____
_____
_____
_____
_____

Book Title

_____

Author _____

Illustrator _____

Genre (tick as many as apply to your book)

- ◯ Adventure
- ◯ Diary
- ◯ Myths and Legends
- ◯ Film/TV
- ◯ sport
- ◯ Historical
- ◯ Information
- ◯ instructions

Three new words I have learnt and what they mean:

1. _____
_____
2. _____
_____
3. _____
_____

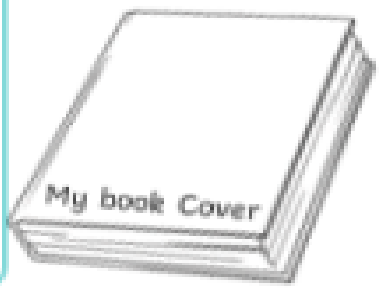

My favourite page:

I liked this page because:

_____
_____
_____
_____
_____
_____
_____

My favourite fact:

_____
_____
_____

My Star Rating

☆☆☆☆☆

Why I rated the book __ stars

_____
_____
_____

This book made me feel

_____ **because**

_____
_____
_____

draw how you felt!

Challenge 1 Maths

Add and subtract 1s

3

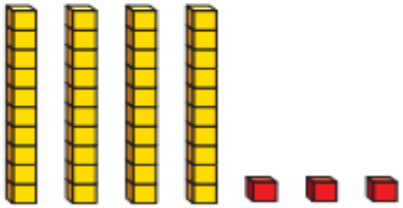

a) Filip has made a number using base 10

What number has Filip made?

b) Rosie also makes a number using base 10

Rosie's number is one more than Filip's number.

What is Rosie's number?

c) Ron's number is 2 more than Filip's number.

What is Ron's number?

d) Dora's number is 1 less than Filip's number.

What is Dora's number?

4 Complete the calculations.

a) 14 + 1 = ☐

b) 22 + 1 = ☐

c) 54 + 1 = ☐

d) ☐ = 1 + 61

e) 19 – 1 = ☐

f) 33 + ☐ = 34

g) 18 = 19 – ☐

h) ☐ = 89 – 1

5 Complete the calculations.

a) 14 + 2 = ☐

b) 22 + 3 = ☐

c) 54 + 4 = ☐

d) ☐ = 5 + 61

e) 19 – 2 = ☐

f) 33 + ☐ = 35

g) 12 = 19 – ☐

h) ☐ = 89 – 3

6 Are the number sentences true or false?

a) 17 + 1 = 1 + 17

b) 17 – 1 = 1 – 17

Talk about your answers with a partner.

Challenge 2 Maths

Add this numbers together using column addition

125 + 231

456 + 125

128 + 265

Challenge 2 task 2

True or false 164 + 128 = 294 (show your workings below)

Challenge 3 Maths

Add this numbers together using column addition

185 + 261

256 + 388

168 + 865

Challenge 3 task 2

True or false 675 + 488 = 1258 (show your workings below)