Terrific Tigers

Please find todays learning tasks below.

The table below explains the tasks and you will find the resources underneath.

Your child will know which challenge they usually access in each subject and which task will be appropriate for them.

Year group: 1 Date: 20.05.20			
English	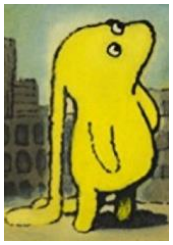 Today we are going to be share the story. Click on the link below https://www.youtube.com/watch?v=OaX_zGZO0Y8 Listen to the story and think about the character of Beegu Today we are going to be writing a description of the character. We need to include lots of adjectives (describing words) in a description. Click on the link here https://www.bbc.co.uk/bitesize/topics/zrqqtfr/articles/zy2r6yc and watch the clip about adjectives and complete the 2 activities. 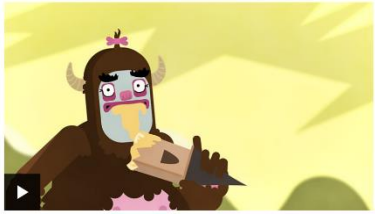		
	Challenge 1	**Challenge 2**	**Challenge 3**
	Today we are going to write a simple sentence about Beegu to describe what she is like. Use the word bank to write some sentences about what Beegu might say. e.g. I am yellow. Don't forget whooshes and flicks and use the sound mats to help. Use capital letters and full stops too. You could make a longer sentence using 'and'.	Draw a picture of Beegu and complete 6 adjectives. Use these and some others to write 2A sentences about the Alien character. Read out your sentences to your adult. Have you remembered to put a comma between your adjectives in your 2A sentences?	Draw a picture of Beegu and complete 10 adjectives. Use these to write a description of the character including 2A sentences, compound sentences and a statement sentence (remember the work completed yesterday). Read out your description to your adult. Have you remembered to put a comma between your adjectives in your 2A sentences? Did you manage to complete a statement sentence?

Maths	Today we are continuing to look at MONEY. Can you name all coins, look at them again and tell your adult what they are. 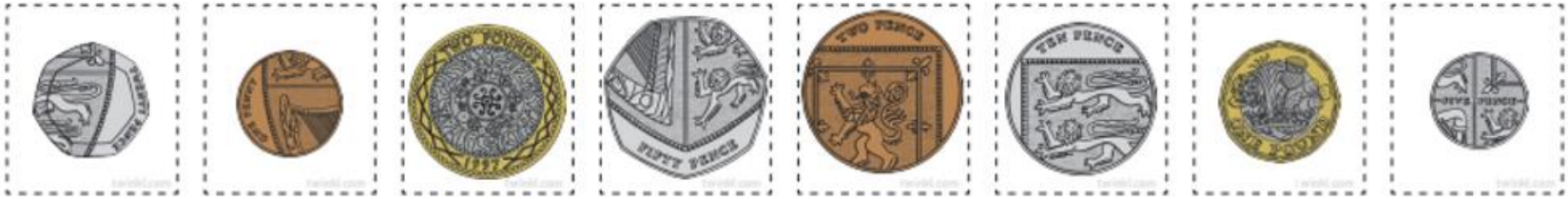		
	Challenge 1	**Challenge 2**	**Challenge 3**
	Today we are looking at and naming notes. Look at real notes if you can or use the sheet below to look at and talk about the notes. *What are the colours of each note?* *Can you describe what £5, £10 and £20 look like?* *What is the same / different about each note?* *How many £5s in £10?* *How many £10s in £20?* Next, can you write the value of each note – write it in your home learning book and take care with the £ sign – it goes at the start before the number! You might need to practise this!	Today we are looking at and naming notes. Use the sheet below or show an adult the name of each note. If you can write down the value of each note and remember to write the pound sign £ (before the number). You might need to practise this! Can you do the extension activity?	Today we are looking at and naming notes. Use the sheet below to make the amount shown. If you cannot print, tell an adult how many of each note you would need to make the total. Can you do the extension activity?
Reading	Go to education city and complete the reading task set for your Challenge.		
Phonics	Practise reading the sounds on the Phase 2 and 3 sound mats below. How many sounds can you say? Have another go and see if you can beat your first score!		Practise reading all of the sounds on Phase 5 sound mat below. Now can you think of a word for each sound? Tell someone in your home which words you know.
Other	Today the focus is Science.		

	At School we went on Autumn and Winter walks to find out about the weather. The current season is Spring but it is changing soon into Summer. Firstly, visit https://www.bbc.co.uk/bitesize/topics/zkvv4wx/articles/zcx3gk7 Then, I want you to carefully go outside and look at what is happening to the plants, trees and weather. • Are there leaves on the trees? What colour are they? • Are the plants flowering or growing? • What is the weather like today? What has it been like recently? Cold or warm, dry or rainy? As a follow up you have a choice. • Use the sheet below (or write in your home learning book) to write about Spring • Draw and label a picture to show the season. We can't wait to see them!

Unless otherwise specified, please complete the tasks in either your home learning book or print out the document below.

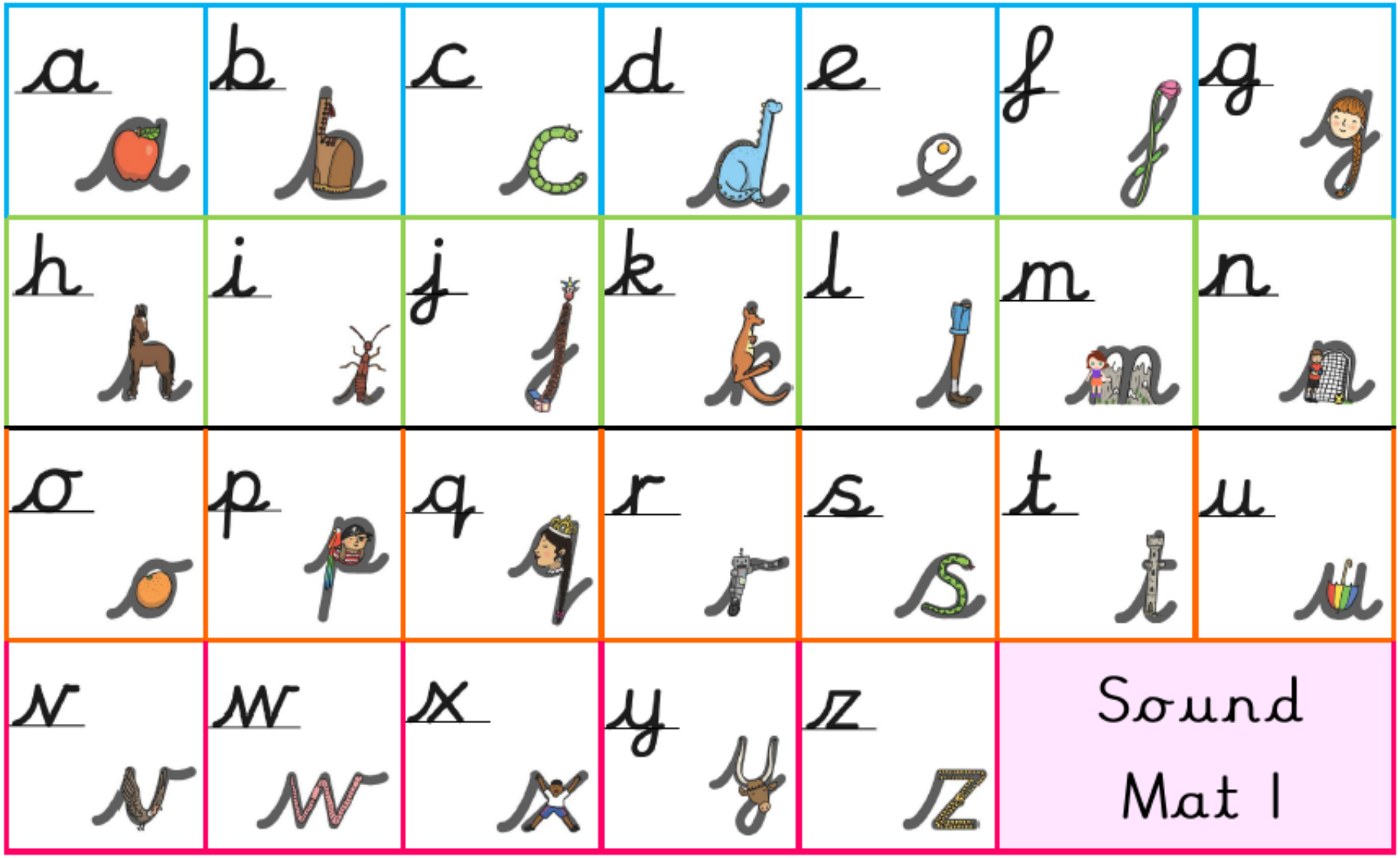
a b c d e f g
h i j k l m n
o p q r s t u
v w x y z
Sound
Mat 1

Sound Mat 2

ng	nk	sh	ch	th	ay	ai	ee	ea
igh	ow	oa	oo	oo	ar	or	ou	ow
oi	oy	er	ir	ur	air	ear	ure	qu

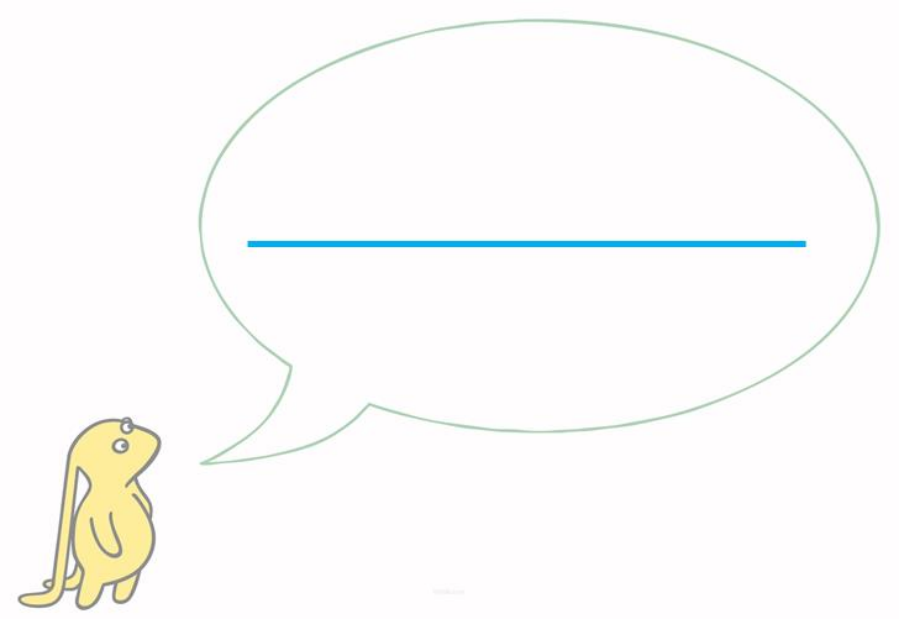

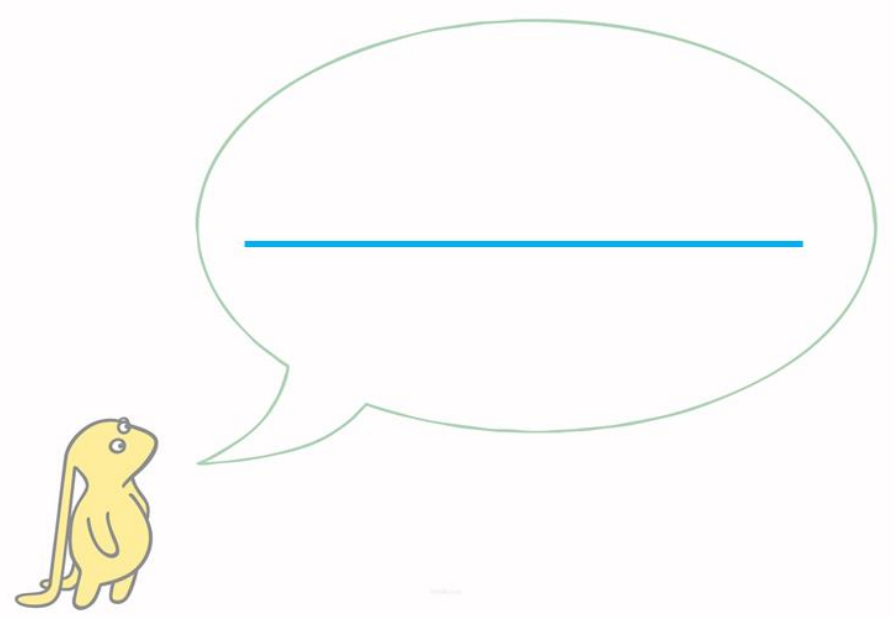

English Challenge 1

Choose a word to make sentences for Beegu to say.

You need a capital letter and full stop and finger spaces!

sad	upset	kind
yellow	worried	funny
lonely	small	friendly

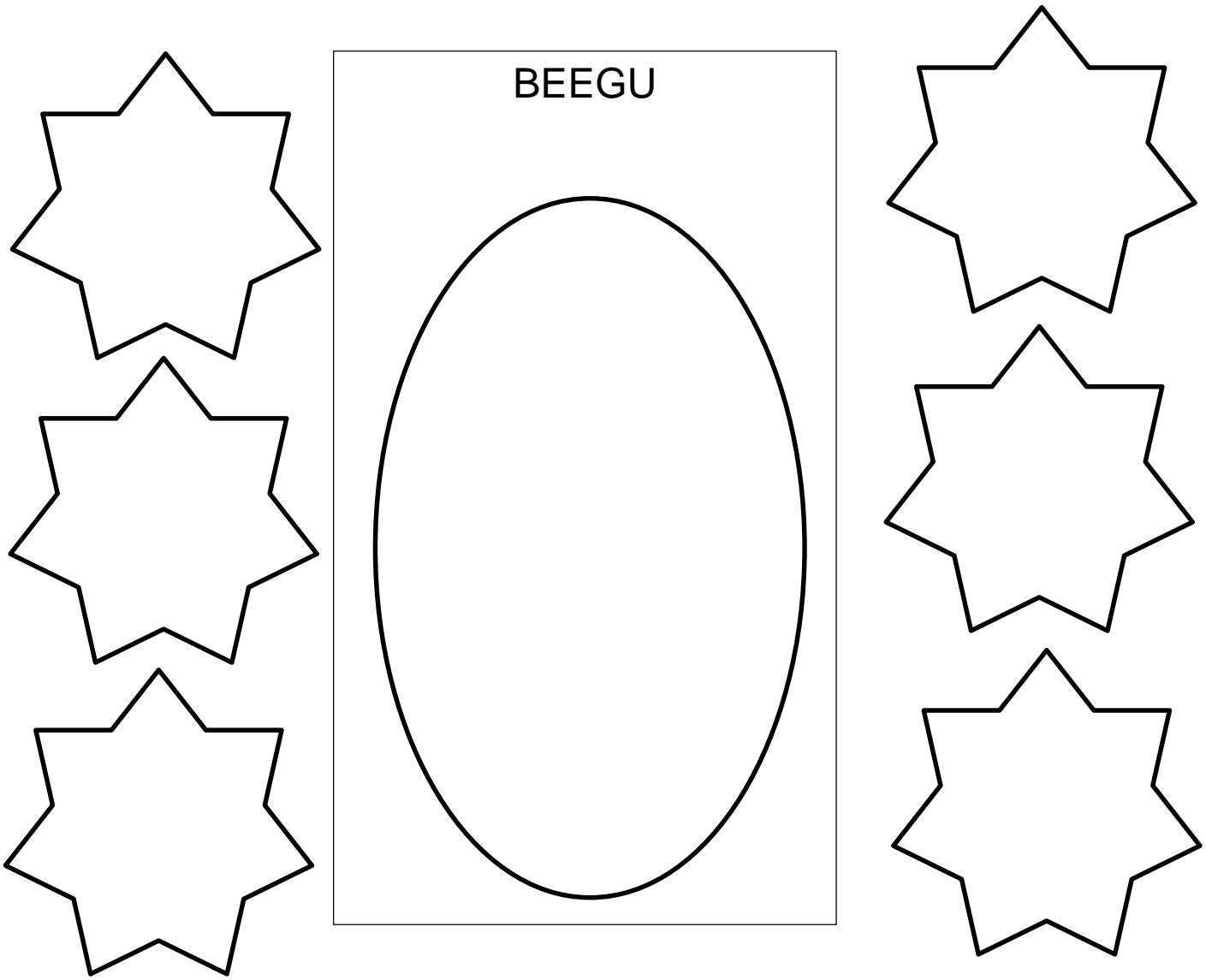

English Challenge 2 Draw the character and then write 6 adjectives in the stars around the picture.

Write some super 2A sentences about the character below.

_____

_____

_____

_____

_____

_____

English Challenge 3 Draw the character and then write lots of adjectives in the banner – try to think about size, shape, colour etc.

BEEGU

Write a super description of the character below, remember to include 2A sentences, compound sentences and a statement sentence if you can!

Challenge 1 and 2 Phonics

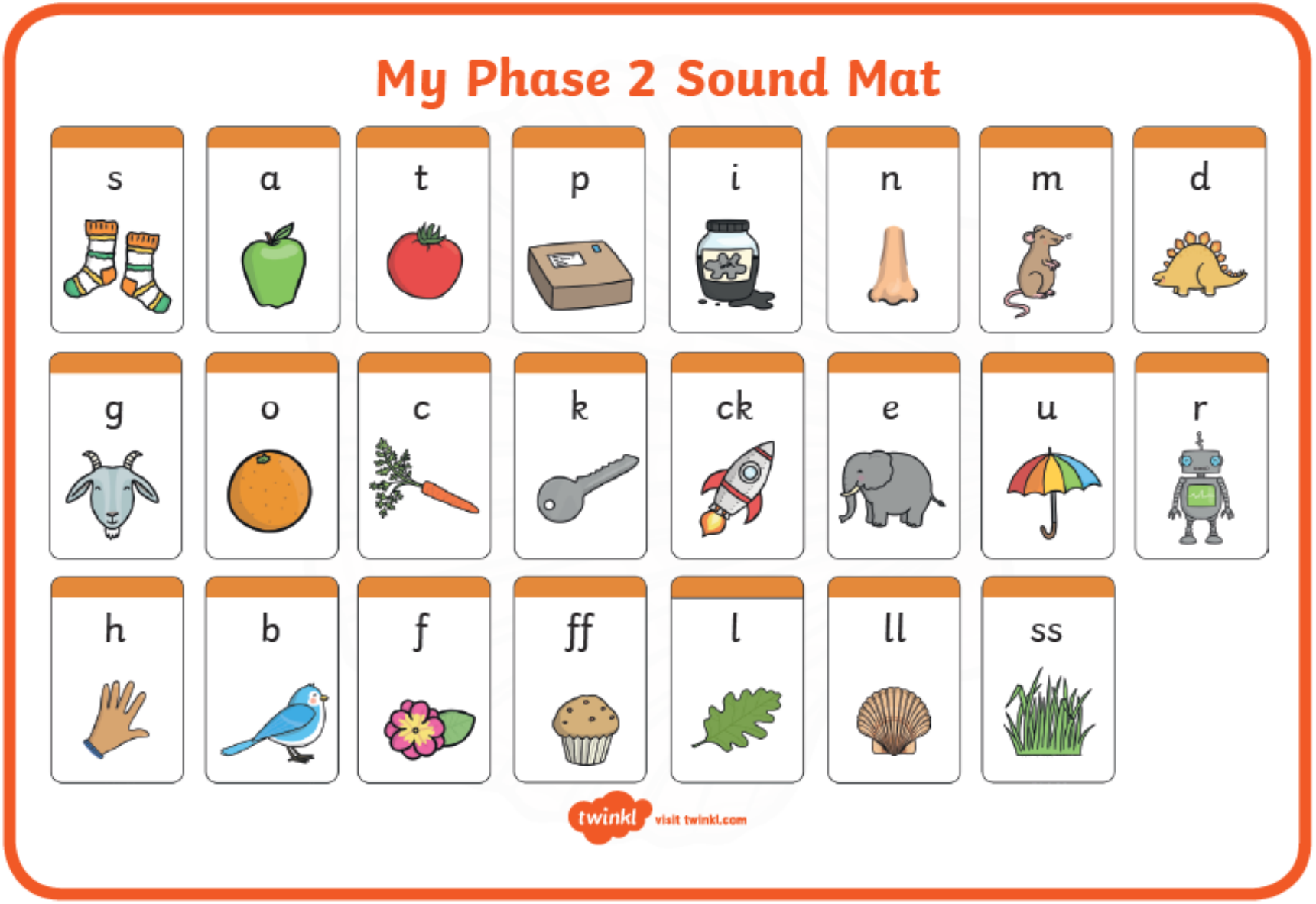

My Phase 3 Sound Mat

j	v	w	x	y	z	zz	qu
ch	sh	th	ng	ai	ee	igh	oa
oo	oo	ar	or	ur	ow	oi	ear
air	ure Pure	er					

twinkl visit twinkl.com

Challenge 3 Phonics

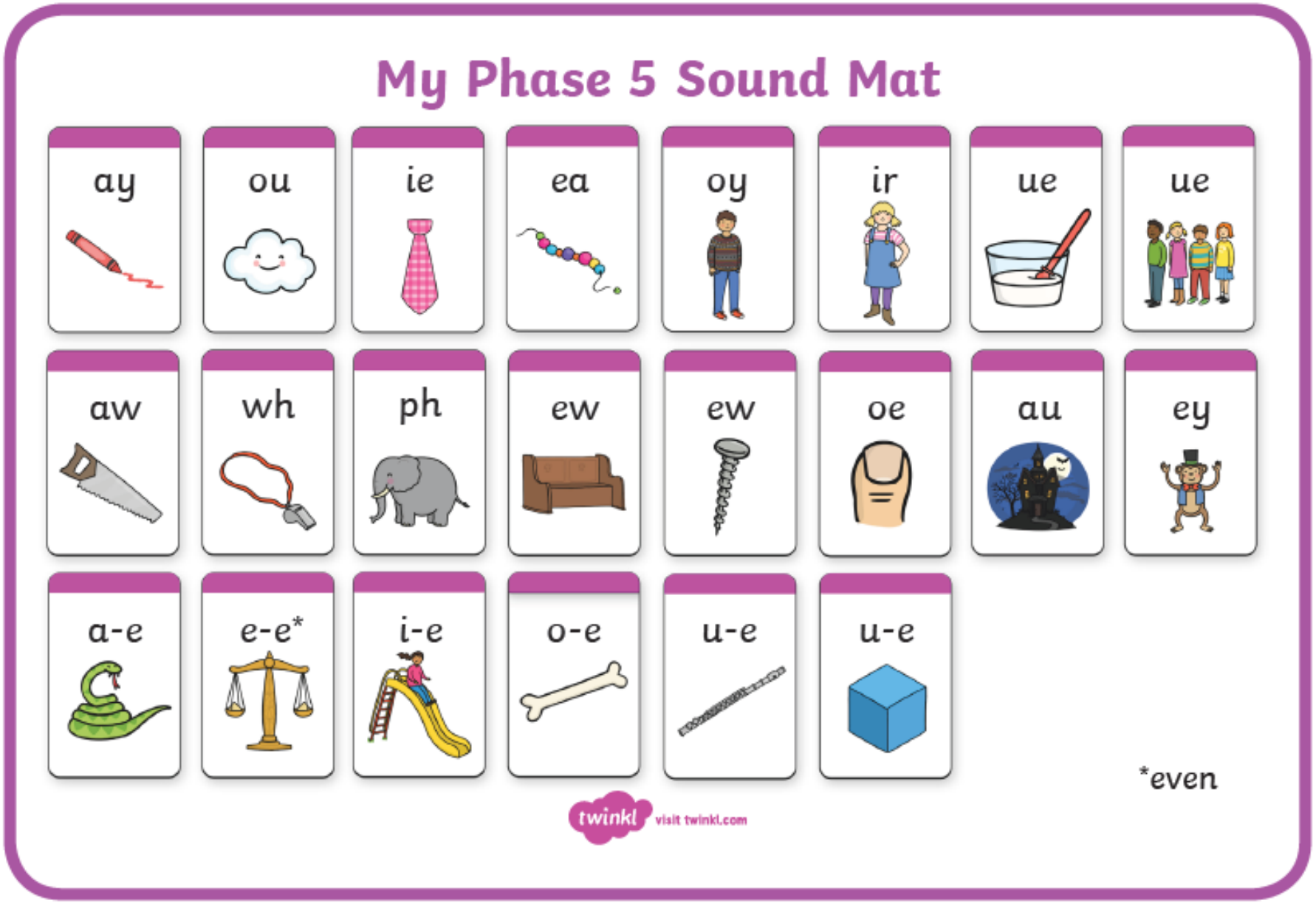

Challenge 1 Maths

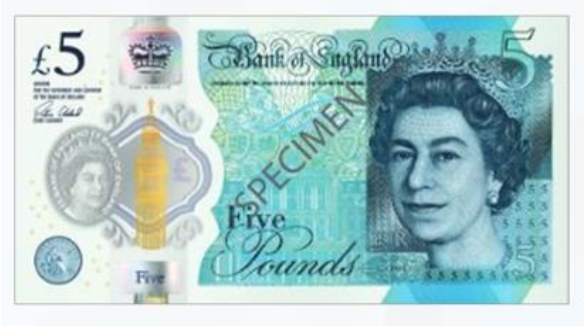

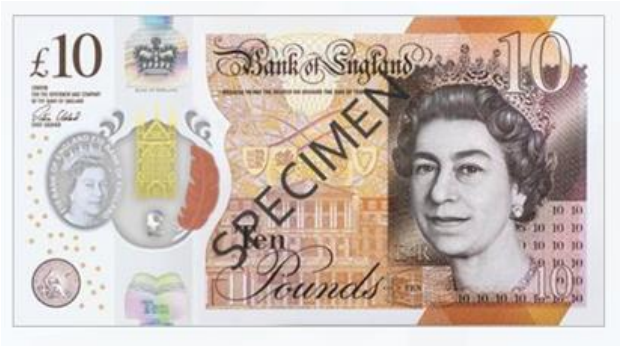

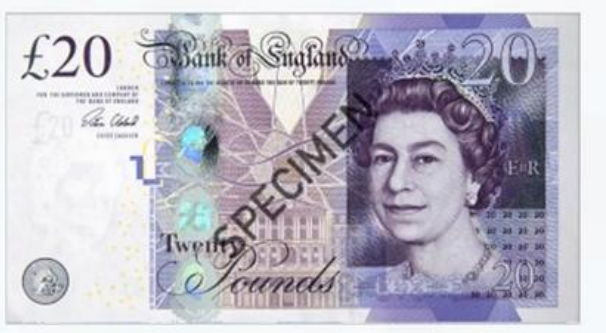

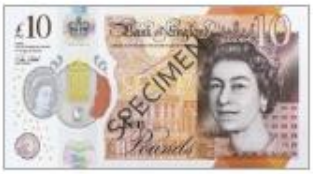	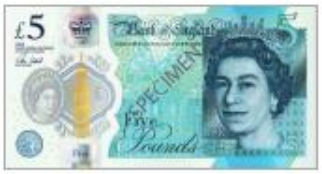	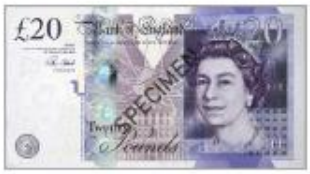

Challenge 2 Maths

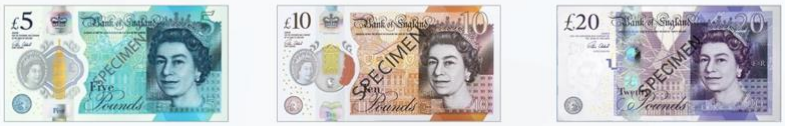

Look at the notes below.

Can you describe them? What is the same? What is different?

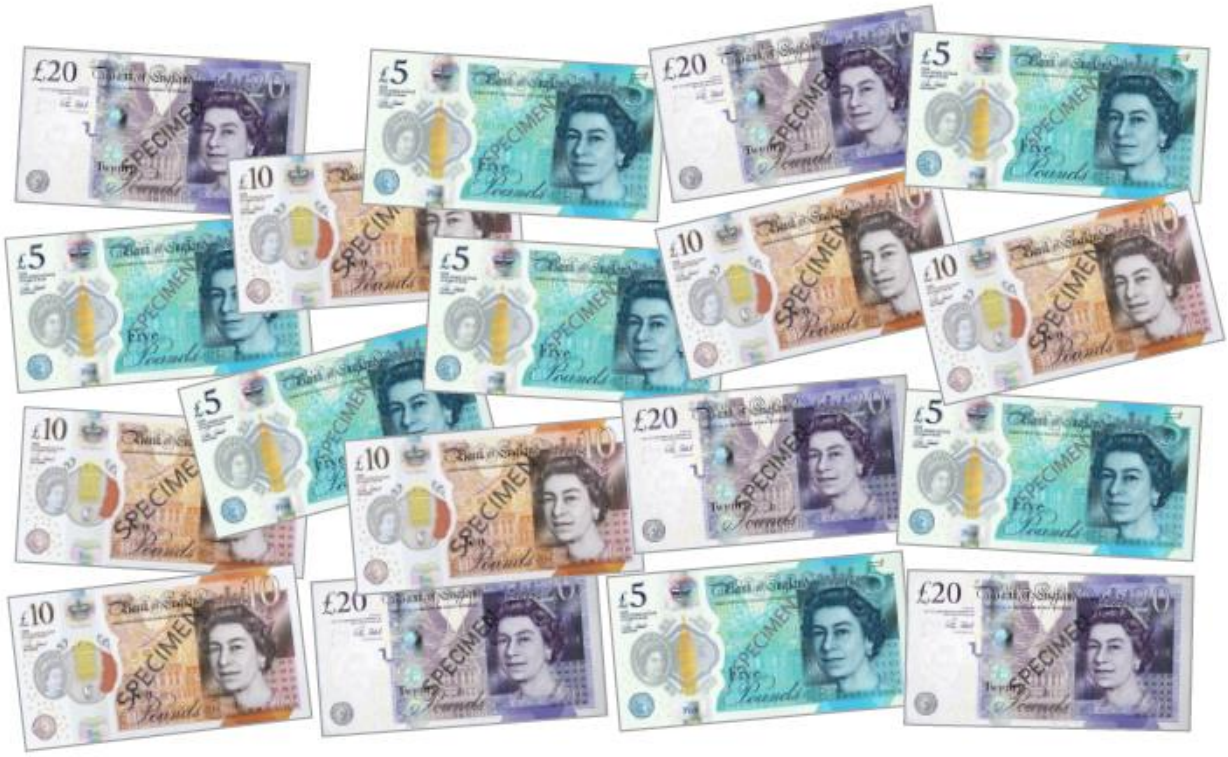

Now look at these notes:

	What is the value?	How many are there?
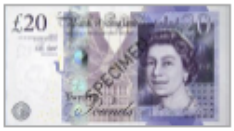		
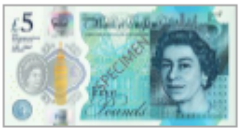		
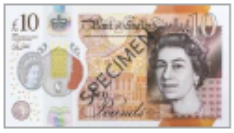		

Challenge 2 Extension

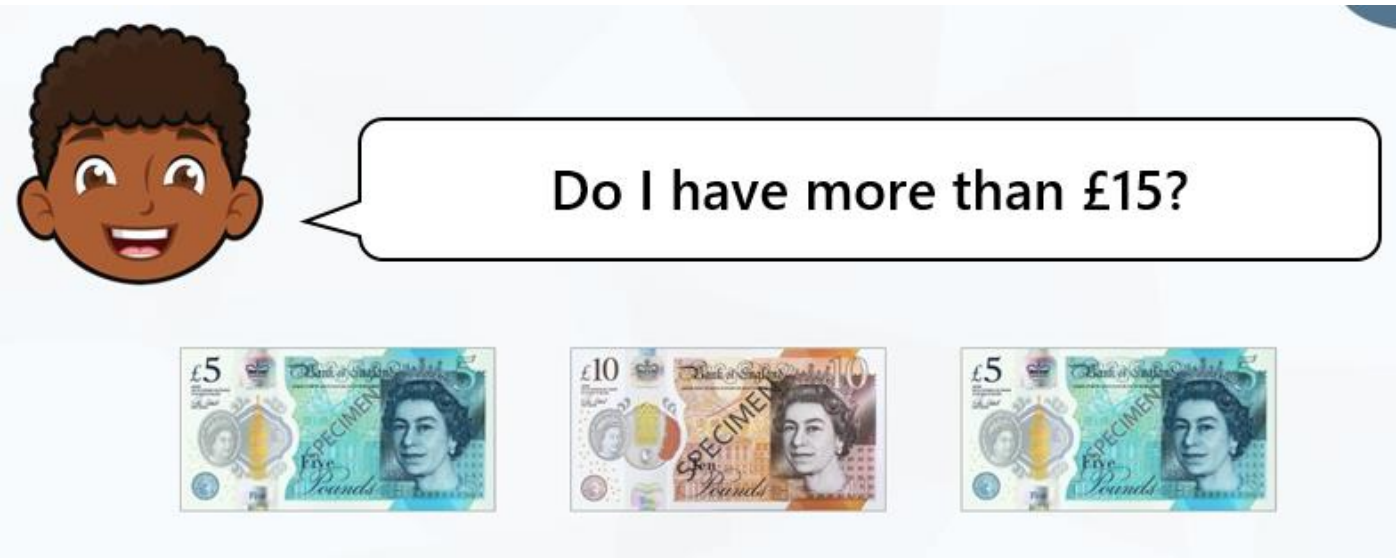

How much has he got?

Challenge 3 Maths

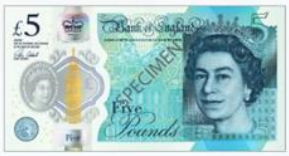

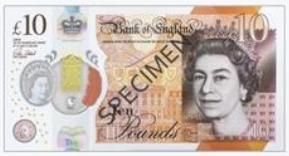

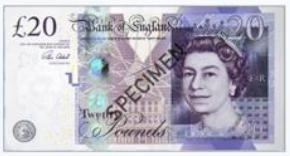

Look at the notes below.

Can you describe them? What is the same? What is different?

Can you write their value? Remember to use the £ sign at the start – you may need to practise this sign!

Colour the coins and notes to show the amounts shown.

£10	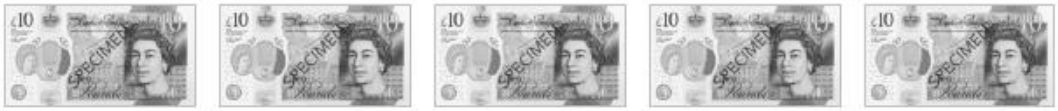
£30	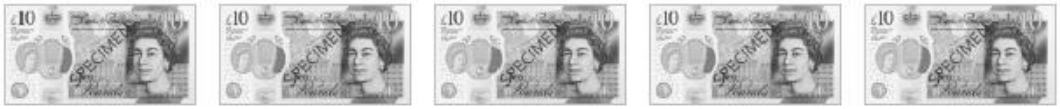
£15	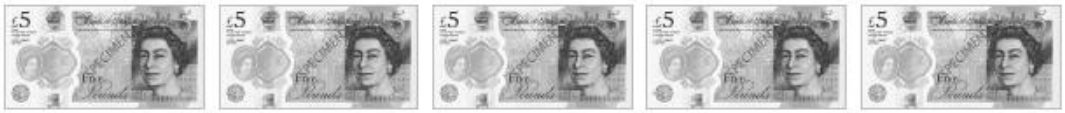
£30	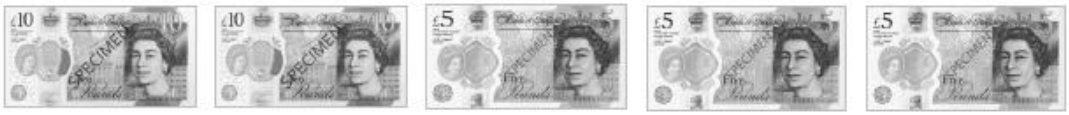

£25	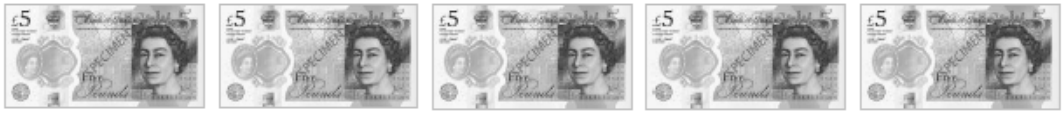
£40	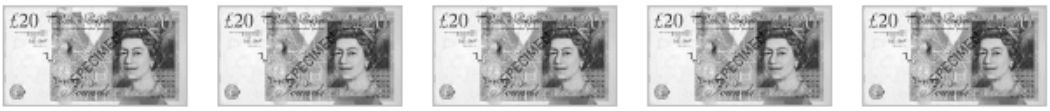
£20	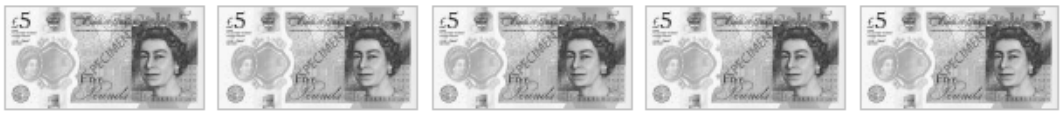
£25	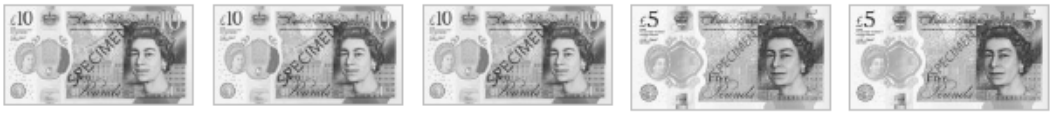

Challenge 3 Extension

Who has the most money? Explain how you know.

Mo	Kat
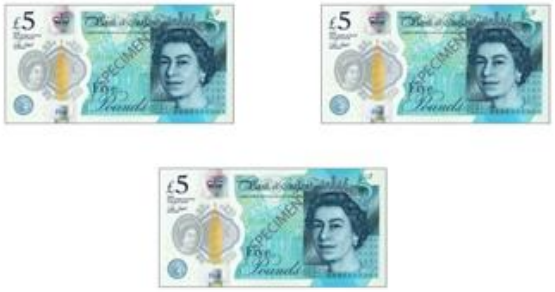	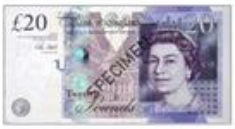

Spring Writing Activity

Write a sentence about each of the spring pictures.
Use the boxes at the top to help you.

flowers 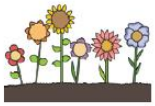

tree 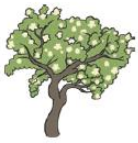

bud 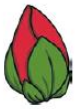

blossom 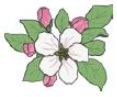

grow 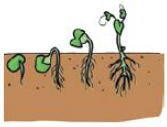

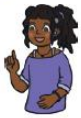

sound it out

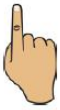

finger spaces

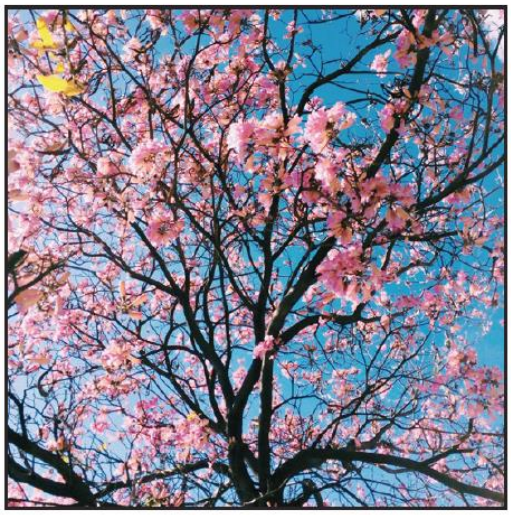

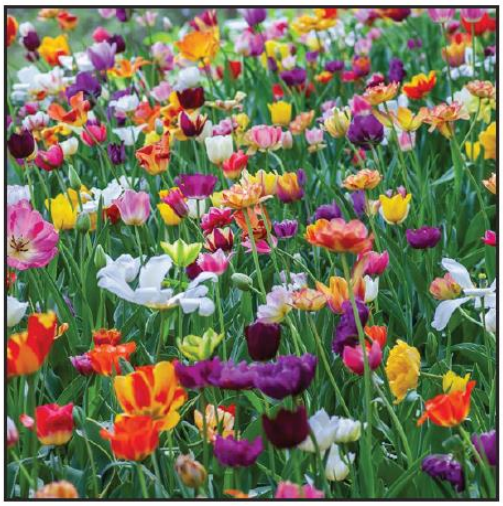

full stop