Year group: 3 Date:			
	Challenge 1	**Challenge 2**	**Challenge 3**
English	Can you watch the video by clicking on the link from the beginning to 38 seconds and then write a mini retell to help you? https://www.literacyshed.com/uglysharkling.html Remember to include: 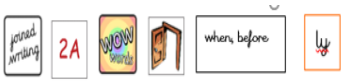 There are spellings to help you.	Create a story map of what you think is inside the fairy tale house? Remember in your story map use: Adverbs Verbs Powerful adjectives Prepositions Use the example to help you.	Create a story map of what you think is inside the fairy tale house? Remember in your story map use: Adverbs Verbs Powerful adjectives Prepositions Use the example to help you.
Maths	a) Pictograms – can you answer the questions on your pictogram? Don't forget to look at the key. b)TTrockstars	a) Can you use the data given to answer the questions? Take care because there are bar charts and pictograms. b)TTrockstars	a) Can you use the information in the pictogram to complete the table and then create a bar chart? b) TTrockstars
Reading/ Spellings	Can you practice writing the spellings and then fill in the missing gaps?	Can you practice writing the spellings and then fill in the missing gaps?	Can you practice writing the spellings and then fill in the missing gaps?
	Don't worry if you have finished your home links book. Why not have a look at the e books that have been added to this week's folder and get stuck into one of those.		
Other	PE- Can you build your own assault course in the garden or in the house (with your parent's permission) and see how quick you can get around it. Can you make it harder or easier for your siblings?		

Challenge 1 spellings

Look and say	Look, say and write	Cover and write	Check and write again
would			
who			
whole			
any			
should			

Fill in the missing word.

1. I ate a _____ banana!
2. I _____ ring my mum.
3. _____ needs to wash their hands?
4. I haven't got _____ left.
5. I _____ like to come to your party.

Challenge 2 and 3 spellings

Look and say	Look, say and write	Cover and write	Check and write again
disappear			
early			
earth			
eight			
enough			

Fill in the missing word.

1. It is too _____ to go to bed!
2. Our planet is called the _____ .
3. A spider has _____ legs.
4. I have had _____ to eat.
5. I don't want the sun to _____ behind the clouds!

Write your own sentences using:

1. disappear 2. early 3. earth 4. eight 5. enough

_____

_____

_____

_____

_____

_____

_____

_____

Challenge 1 English

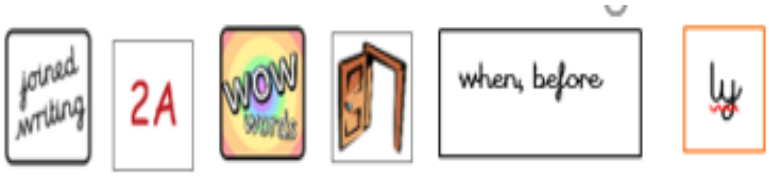

Vocabulary to help

Spellings to help:

Spellings

Spider Harry hairy

black large cuddly

goggles curly hair

ly words

Carefully Happily

Openers

Just then Suddenly

Next Today

At that moment

because

when

before

Example sentence:

At that moment, Harry was sitting happily in the car because he was going to the seaside with his best friend, who was a large, hairy spider.

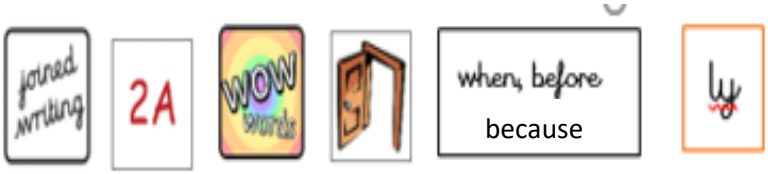

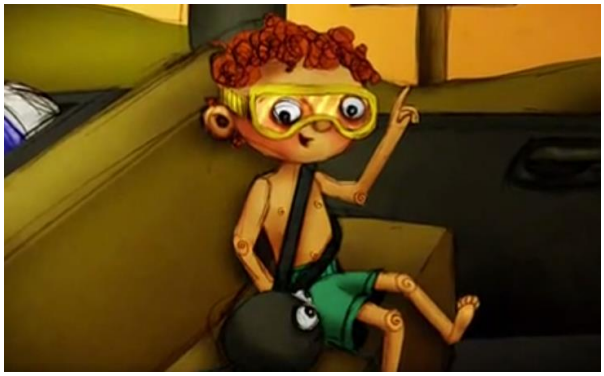

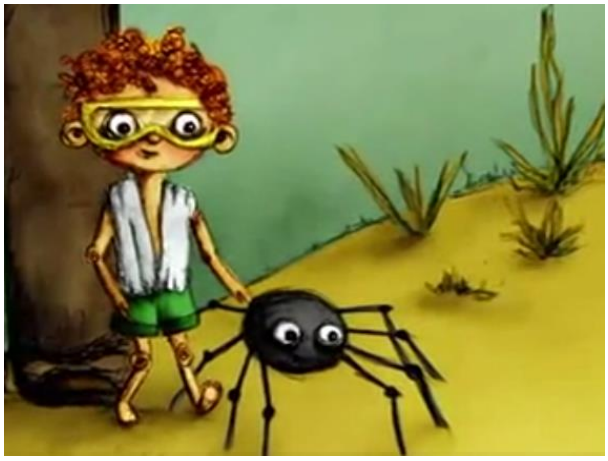

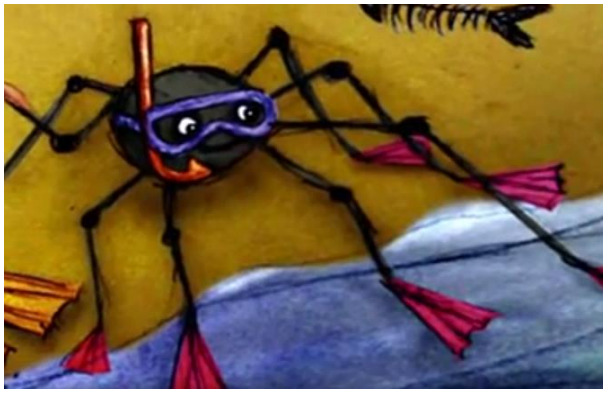

Challenge 1 – write a retell for each picture after watching the video.

Look at the example sentence on the page above.

Challenge 2 and 3 English – use this picture or the one you drew yesterday to create a story map of what you think is inside the house. Remember to write key words with your pictures.

In your key words include some powerful verbs, powerful adjectives adverbs, prepositions and sentence openers.

Example

Curiously, crept towards the door at the front of the house.

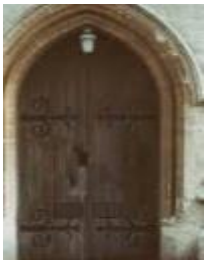

Inside the door was glistening lights shining brightly

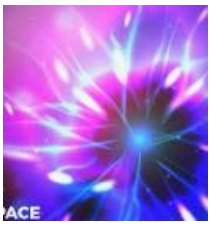

Above me was beautiful colours which reflected in the glorious mirrors.

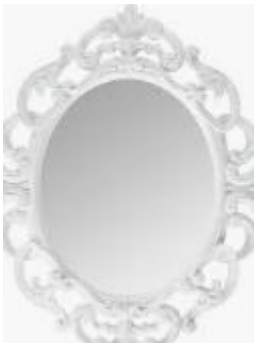

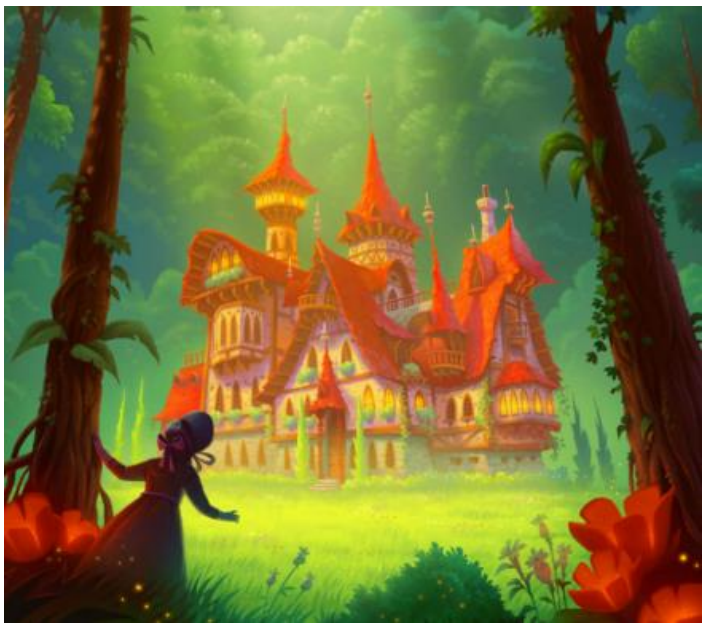

Maths challenge 1

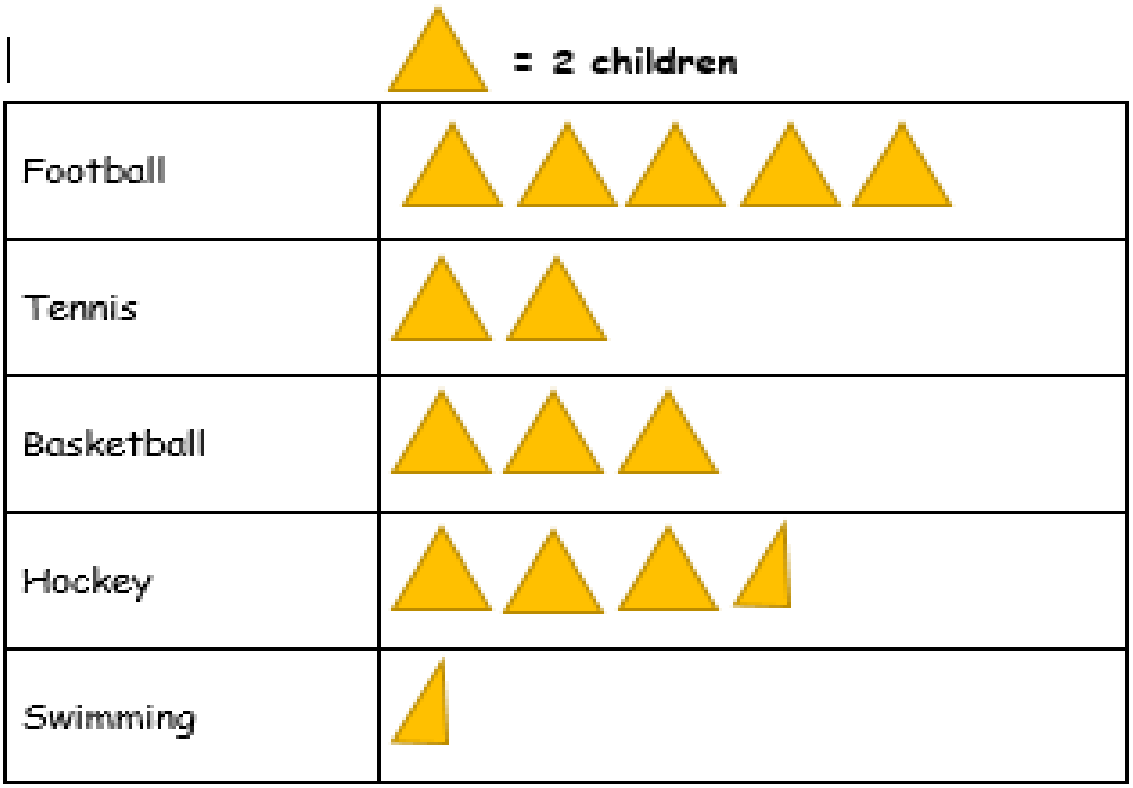

Which is the least popular sport? _____

Which is the most popular sport? _____

How many children voted for football and swimming? ___ + ___ = ___

How many children voted for football and tennis? ___ + ___ = ___

How many children voted for hockey, basketball and swimming? ___ + ___ + ___ = ___

How many children voted for hockey, basketball and tennis? ___ + ___ + ___ = ___

Maths challenge 2

Interpret charts

1 The pictogram shows the number of ice creams sold in a shop.

Ice cream flavour	Number of ice creams sold
vanilla	
chocolate	
strawberry	
mint choc	

Key = 2 ice creams

a) How many vanilla ice creams were sold?

b)

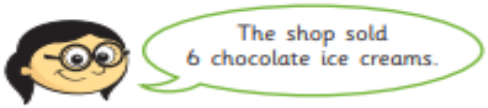

What mistake has Annie made?

c) How many chocolate ice creams were sold?

d) How many strawberry ice creams were sold?

e) Seven mint choc ice creams were sold.
Complete the pictogram to show this.

2

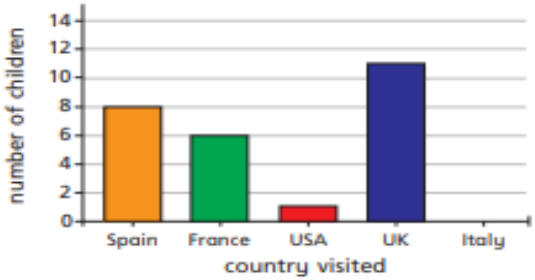

The bar chart shows the number of children who went on holiday to some different countries.

a) Complete the table using the information in the bar chart.

Country	Number of of children visiting
Spain	
France	
USA	
UK	
Italy	

b) Complete the pictogram using the information in the bar chart.

Country	Number of of children visiting
Spain	
France	
USA	
UK	
Italy	

Key = 4 children

© White Rose Maths 2020

Maths challenge 3 -

Part 1 - use the information from the pictogram to complete the table

Class	Weekly awards for a tidy classroom (☺ = 3 awards)
Reception	☺☺☺☺
Year 1	☺☺☺ +1
Year 2	☺☺
Year 3	☺☺ +2
Year 4	☺
Year 5	☺
Year 6	☺☺ +1

Transfer the information from the weekly awards table to the table below.

Class	Number of awards
YR	
Y1	
Y2	6
Y3	
Y4	
Y5	
Y6	

Part 2 - Next draw a bar chart from the information in the table by using the grid paper on the next page to help you.

Task 2 - Then write 2 questions to ask people on your bar chart..