Year group: 3 Date:			
	Challenge 1	**Challenge 2**	**Challenge 3**
English	Can you use the alternative words for said given to complete the speech sentences? Rewrite out each sentence with your chosen alternative word for said.	Your task is to write a letter to the author of a book you have enjoyed, inviting him/her to come to talk to the class. Remember to tell the author about one of his/her books that you have read saying why you have enjoyed it Use the letter guidance below to help you.	Your task is to write a letter to the author of a book you have enjoyed, inviting him/her to come to talk to the class. Remember to tell the author about one of his/her books that you have read saying why you have enjoyed it Use the letter guidance below to help you.
Maths	A) Can you find 10 more and 10 less? B) Practice your 5 times tables on hit the button https://www.topmarks.co.uk/maths-games/hit-the-button .	A) Can you add a 2 and 3 digit numbers crossing 10? B) Practice your times tables on hit the button https://www.topmarks.co.uk/maths-games/hit-the-button	A) Can you subtract a 2-digit number from a 3 digit number crossing 10 and 100? B) Practice your times tables on tt rock stars
Reading/ spelling	Please read 2 pages of your favourite book and record in your home school links books. Spellings – Can you practice writing the numbers in words given?	Please read 2 pages of your favourite book and record in your home school links books. Spellings – Can you practice writing the numbers in words given?	Please read 2 pages of your favourite book and record in your home school links books. Spellings – Can you write the given sentences with the correct missing words?
Other	PHSRE- In this strange time of being stuck in the house. I want you to think of the things you miss doing at school. This may be playing with friends, talking to your teachers. I want you to write a list of 5 things that you miss so when we are all back in the classroom we can make a jar of the things that you miss and pull one out each day and complete it. Have fun ☺		

Challenge 1 English - Write out each sentence and add an alternative word to said.

Finding Alternatives to 'Said'

Find interesting alternatives for these sentences:

1. "I love ice cream!" _____ Hannah.
2. "Where are you going?" _____ Mohammed.
3. "Bring a coat," _____ mum.
4. "Don't forget the bandages," _____ the paramedic.
5. "Stop that!" _____ the headmaster.
6. "Oh no!" _____ Kennith.
7. "Don't make a sound," _____ Sarah.
8. "I've lost my doll," _____ Susie.
9. "Where are the car keys?" _____ dad.
10. "There's nothing like a good hot bath," _____ Jimmy.
11. "What's in this?" _____ Ahmed.

complained	asked
screamed	yelled
spoke	told
hollered	sighed
howled	grinned
cried	squawked
wailed	replied
peeped	called
shouted	laughed
whispered	answered
exclaimed	thought
squealed	expressed
observed	instructed

Challenge 2 and 3 – planning sheet for your letter.

How will you begin your letter?

How will you end your letter?

Book you have enjoyed:

Author's name:

Characters you liked:

Parts of the book you liked best:

Challenge 2 and 3 – guidance on setting out your letter.

Writing a Letter

There are some special rules you should follow when writing a letter.
Here is an example of how to write a letter.

Date

Address of the sender

Dear_____,

(the person/people you are sending the letter to)

Your message

Say goodbye

99 Toytown Avenue,
Arklow,
Co. Wicklow,
W45321
IRELAND

8th June 2017

Dear John and Amy,

I hope you are well. I am writing to say thank you for the lovely gift you sent me for my birthday. The coat is beautiful and I am wearing it a lot. Please come to visit again soon.

Love from,
Susie

twinkl
visit twinkl.com

Challenge 1 and 2 spellings

Look and say	Look, say and write	Cover and write
eleven		
twelve		
thirteen		
fourteen		
fifteen		
sixteen		
seventeen		
eighteen		
nineteen		
twenty		

Challenge 3 spellings – rewrite each sentence with missing word

Use the word bank to fill in the missing words in these sentences:

1. She couldn't _____ the last question on the test.

2. Jack was playing outside and _____ threw his ball over the fence.

3. When Mr Monty _____(ed) at the train station, he had to stand in the queue to buy a ticket.

4. Fish can _____ under water.

5. The magician made a rabbit _____ out of his hat.

6. Mrs Laney told the class: "Always stand up for what you _____ in!"

7. It was Sarah's first day in the new school. She took a deep _____ and entered the classroom.

Word bank: appear, breath, breathe, accidentally, answer, arrive, believe.

Challenge 1 Maths

10 more and 10 less

1

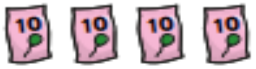

a) Dani has some balloons.

How many balloons does Dani have?

She buys one more bag of balloons.

How many balloons does Dani have now?

b)

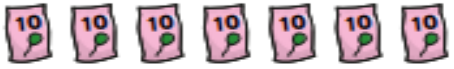

Mo has some balloons.

How many balloons does Mo have?

He gives one bag of balloons to his friend.

How many balloons does Mo have now?

2 Complete the tables.

a)

10 less	Number	10 more
	21	

b)

10 less	Number	10 more

c)

10 less	Number	10 more

3 Use a hundred square.

a) Circle the number 15

Colour in red the number that is 10 more than 15

Colour in blue the number that is 10 less than 15

b) Circle the number 43

Colour in red the number that is 10 more than 43

Colour in blue the number that is 10 less than 43

c) Circle the number 70

Colour in red the number that is 10 more than 70

Colour in blue the number that is 10 less than 70

d) What do you notice about your answers to part a), b) and c)?

4 Complete the sentences.

a) 10 more than 13 is ☐

b) 10 less than 81 is ☐

c) 10 more than ☐ is 60

d) 10 less than ☐ is 87

5 Is the statement true or false?

When finding 10 more or 10 less, the ones column doesn't change.

Challenge 2 Maths

Add 2-digit and 3-digit numbers – crossing 10 or 100

1

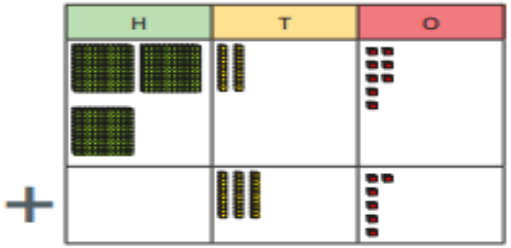

Use the place value chart to work out 328 + 36

		H	T	O	
		3	2	8	
	+		3	6	

2 Work out the additions.

a)

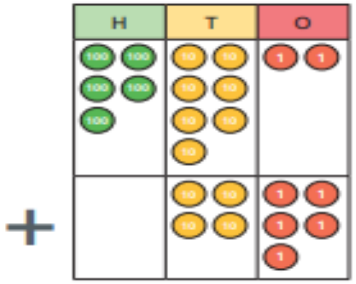

572 + 45

		H	T	O	
		5	7	2	
	+		4	5	

b) 754 + 66

		H	T	O	
		7	5	4	
	+		6	6	

3 Work out the additions.

a)

		H	T	O	
		1	7	5	
	+		7	2	

b)

		H	T	O	
		3	0	7	
	+		8	4	

c) 35 kg + 239 kg

d) 845 + 72

e) 436 + 85

f) £739 + £68

4 Ron works out 476 + 35

What mistake has Ron made?

Work out the correct answer.

```
  4 7 6
+ 3 5
  8 2 6
```

5

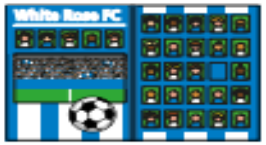

Alex collects stickers.

She has collected 286 stickers.

She only needs 69 more stickers to fill the album.

How many stickers does the album hold when full?

Challenge 3 Maths

Subtract 2-digit numbers from 3-digit numbers – crossing 10 or 100

1

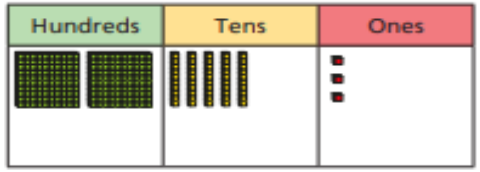

Use base 10 to make the number 253

Subtract 27 from 253

a) Show a partner the method you used.

b) Complete the column subtraction.

		H	T	O	
		2	5	3	
	–		2	7	

2

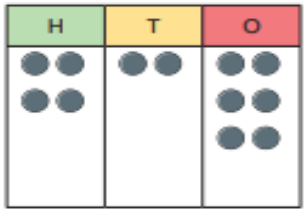

Work out 426 – 82

		H	T	O	
		4	2	6	
	–		8	2	

3 Work out the subtractions.

a)

		H	T	O	
		2	6	5	
	–		3	8	

b)

		H	T	O	
		1	7	2	
	–		3	9	

c) 538 – 75

d) 212 cm – 42 cm

e) 413 – 65

f) 847 – 79

4 A film is shown 3 times in a day.

The table shows how many children watch each showing.

Showing time	11 am	3 pm	7 pm
Number of children	462	295	78

How many more children watch the 11 am showing than the 7 pm showing?

5 Find the missing values.

a)

728	
45	

b)

650		
38	53	