Welcome back! We hope you had an amazing Easter and ate lots of chocolate ☺

Year group: 3 Date:			
	Challenge 1	**Challenge 2**	**Challenge 3**
English	Write a description for each picture. Try to include: 2A and, but, when, because Sentence opener Joined writing	Can you write a set of instructions on how to make a cake? Try to include: A range of openers A list of equipment and ingredients	Can you write a set of instructions on how to make a cake? Try to include: A range of openers Include adverbs A list of equipment and ingredients
Maths	A) Can you answer the questions on calculations? B) Practice writing out your 2 and 5 times tables.	A) Add 3 digit and 2 digit numbers. B) Practice your times tables on hit the button https://www.topmarks.co.uk/maths-games/hit-the-button	A) Subtract a 2 digit number from a 3 digit number. B) Practice your times tables on hit the button. https://www.topmarks.co.uk/maths-games/hit-the-button
Reading/ spelling	Please read 2 pages of your favourite book and record in your home school links books. Spellings – Can you write the spellings given in a sentence.	Please read 2 pages of your favourite book and record in your home school links books. Spellings – Can you write the spellings given in a sentence and answer the grammar questions?	Please read 2 pages of your favourite book and record in your home school links books. Spellings – Can you write the spellings given in a sentence and answer the grammar questions?
Other	PE – Lets get up and active with Joe Wicks. Don't worry if you have missed the live work out you can watch it at any time, just click on the link below and click on Monday 20th March https://www.youtube.com/user/thebodycoach1		

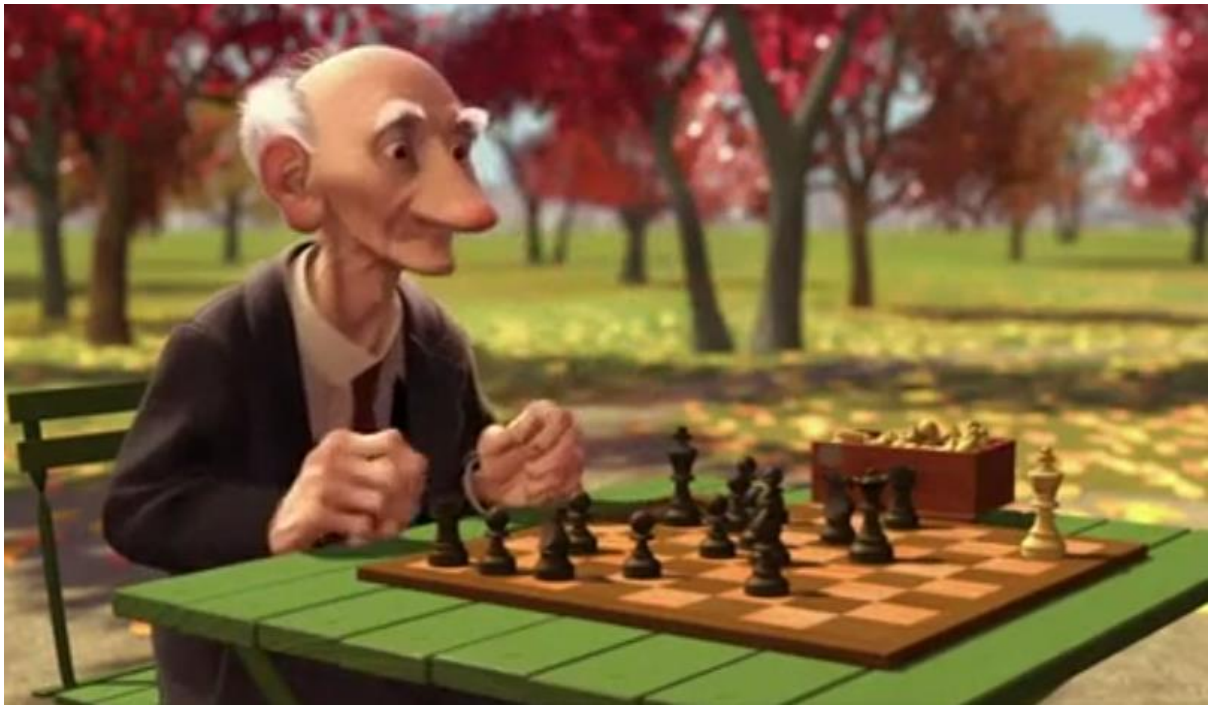

Challenge one English – Can you describe this picture in sentences.

Try to include:

2A

and, but, when, because

Sentence opener

ly words

Joined writing

Spellings to help you

trees wooden table chess board chess pieces grey old
large leaves floor tie shirt jacket eyebrows

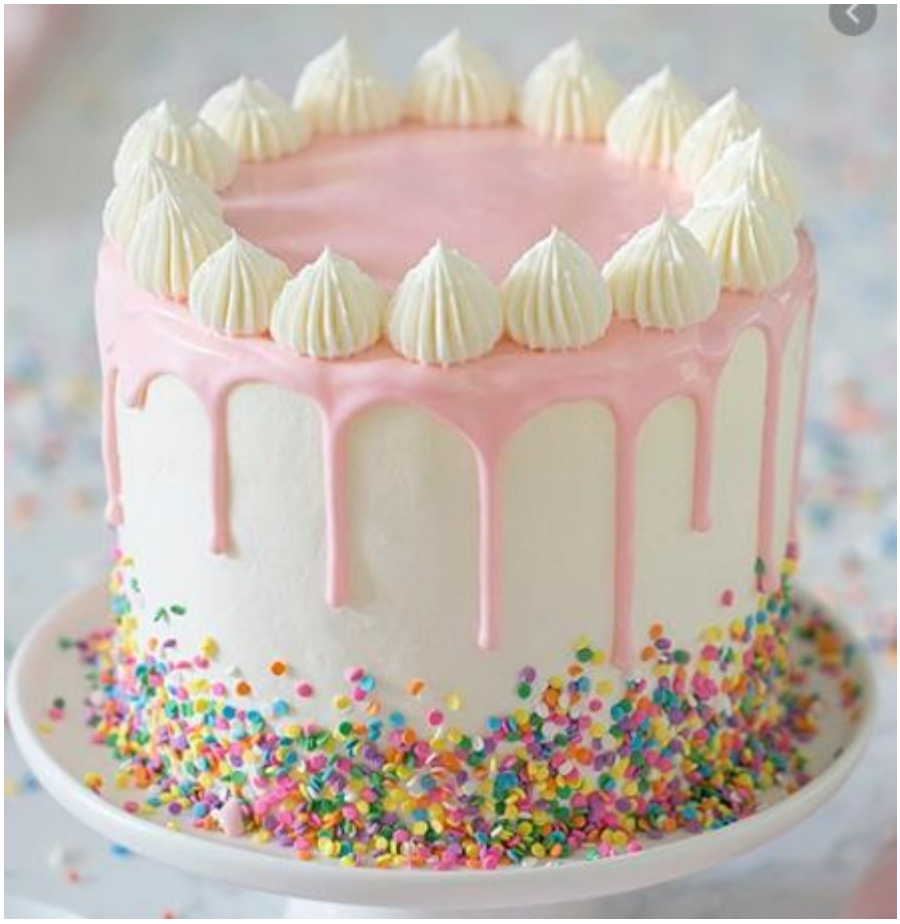

Challenge 2 and 3 English

Can you write a set of instructions to bake a cake?

Try to include a list of ingredients and equipment.

Remember to start your instructions with a range of openers. Examples include:

First,, Next, Now, Gently, Carefully, Slowly, Finally

Challenge 1 Spellings

Can you write each of these spellings in a sentence?

- when
- which
- who
- they

Challenge 2 and 3 spellings and times tables

Circle the two prepositions in the sentence

Before I get into bed, I put my reading book on my pillow.

write these words in a sentence

accept

answer

fruit

would

which

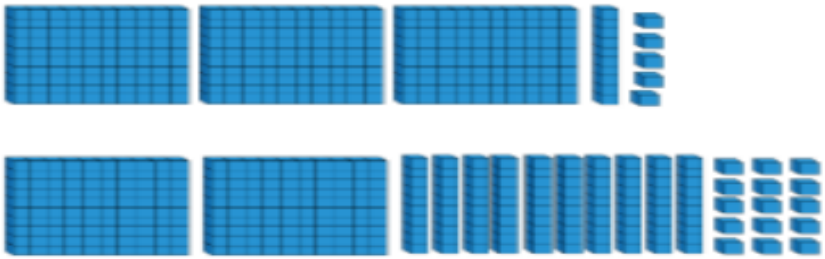

Which child has made the number 315?

Explain how you know.

3 X 2 6 X4

3 X 8 12 X 3

4 X 9 9 X 3

11 X 4 3 X 3

Activ
Go to

Challenge 1 Maths

Check calculations

1 Draw tens and ones to represent the calculations.

a) 13 + 3 = 16
b) 4 + 9 = 13
c) 15 – 1 = 14
d) 20 – 12 = 8

Example

13 + 3 = 16

1 ... + ... = 1 .....

2

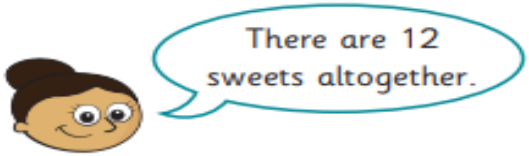

A bag of sweets has 8 red sweets and 3 yellow sweets.

Is Dora correct?

Draw a picture to show how you know.

3 Which calculations can be used to check 14 + 3 = 17

14 – 3 17 – 3 3 – 14 17 – 14

Subtract: 15 - 6 =

4 Use inverse operations to check 9 + 6 = 15

9	6
15	

5 Is this true or false?

18 – 4 = 14

Explain how you know.

6

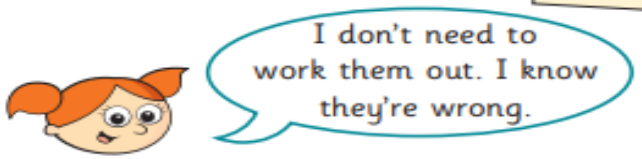

Jack is answering some maths questions.

Alex is checking Jack's workings.

4 + 5 = 19

15 – 3 = 18

4 = 20 – 6

How does Alex know this?

Challenge 2 Maths

Add 3-digit and 2-digit numbers – crossing 100

1 Use base 10 to help you work out the additions.

a) 261 + 10 **b)** 261 + 20 **c)** 261 + 30 **d)** 261 + 40

What do you notice?

2 Complete the additions.

a)

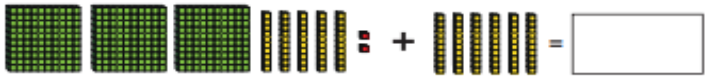

b)

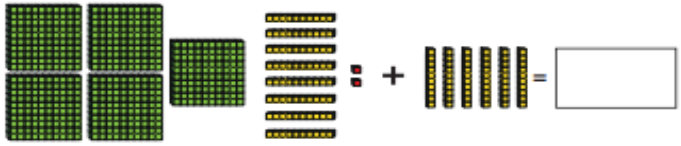

3

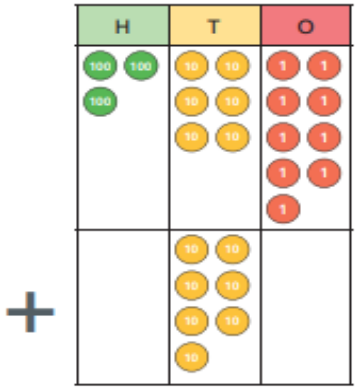

Work out the addition.

Use the place value chart to help you.

369 + 70

4

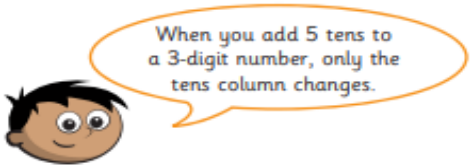

Write three examples to show Amir is wrong.

5 Complete the number sentences.

a) 452 + 70 = ☐ **d)** 84 + 70 = ☐ **g)** 171 + 50 + 20 = ☐

b) 692 + 60 = ☐ **e)** 30 + 784 = ☐ **h)** 256 + 50 + 30 = ☐

c) 357 + 70 = ☐ **f)** ☐ = 712 + 90

6 Complete the number sentences.

349 + ☐ = 429 359 + ☐ = 429

339 + ☐ = 429 ☐ + 399 = 429

7 Find the missing digits.

a) 772 + _0 = 812 **b)** 3_4 + 60 = 454

772 + _0 = 822 3_4 + 60 = 444

772 + _0 = 852 3_4 + 60 = 414

Acti
Go to

Challenge 3 Maths

Subtract a 2-digit number from a 3-digit number – crossing 100

1 Use base 10 to make the number 235

a) Work out the subtraction.

235 – 20

b) Work out the subtraction.

235 – 30

c) Show how you can work out 235 – 50 using base 10

Talk to a partner about how you did it.

d) Work out the subtractions.

235 – 50 235 – 70 235 – 90

2 Work out the subtractions.

a)

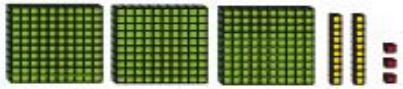

323 – 60

b)

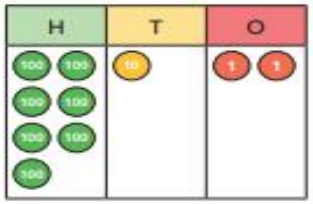

712 – 40

3

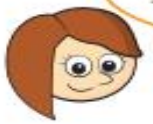

You can't subtract 70 from 624 as you don't have enough tens.

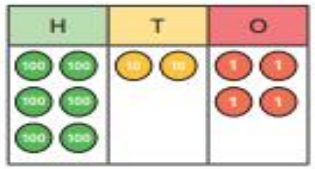

Rosie is wrong.

How do we know?

4 Complete the number sentences.

a) 720 – 60 = ☐

b) 338 – 40 = ☐

c) 248 – 60 = ☐

d) 937 – 50 = ☐

e) 716 – 50 = ☐

f) ☐ = 528 – 90

g) 319 – 20 = ☐

h) 703 – 80 = ☐

5 The answer to the subtraction is 358

Find all the possible missing digits.

4_8 – _0 = 358