Terrific Tigers

Please find todays learning tasks below.

The table below explains the tasks and you will find the resources underneath. Your child will know which challenge they usually access in each subject and which task will be appropriate for them (it's also in their red home learning book).

Unless otherwise specified , please complete the tasks in either your home learning book or on a word document.

Year group: 1 Date: 26th March

	Challenge 1	**Challenge 2**	**Challenge 3**
English	Practise saying the sounds on **sound mat 1** which you can find below and also on the Home learning page. Can you write the letters neatly in your home learning book, or a sheet of paper if not?	In your book practise writing the alphabet as capital and lower case letters. Aa Bb Cc… Follow the link below: http://www.crickweb.co.uk/ks1literacy.html and complete the alphabetical order activity on this website. There are different challenges getting more tricky as you go through them!	
	Look at the picture below and write phrases about what you can see… A sad mum A dog and a mop Mum and a cat **Extension:** Write a sentence about the picture e.g. I can see a sad Mum and a cat. Look at the dog with a mop.	Following on from the work over the last couple days on nocturnal animals complete the alphabetical order tasks below. Put the words in alphabetical order and then try to write a sentence for some of the words.	Complete the alphabetical order activity below, putting the words given in order and then complete a super sentence for each word.
Maths	**Practise counting to 20 and back!** **Numbers to 30:** Can you complete the number lines below?	**Practise counting to 30 and back!** **Numbers to 50:** Use the grid below to choose three numbers and then put them in order, smallest to largest.	**Practise counting to 50 and back!** **Numbers to 50:** Look at the sets of numbers on the sheet below. Are they ordered correctly? Can you order them?

	Extension: choose three numbers 0-30 and put them in the correct order smallest to biggest.	**Extension**: Can you order four of the numbers? Can you order three numbers biggest to smallest?	**Extension**: Can you write your own Spot the mistake and solve it?
Phonics/ Reading	Go to https://www.phonicsbloom.com/uk/game/fishy-phonics?phase=2 And select phase 2 set 5. Can you catch the right word? Try the hard setting.	Go to https://www.phonicsbloom.com/uk/game/alien-escape?phase=4 and practise spelling the words.	Go to https://www.phonicsbloom.com/uk/game/phonics-frog?phase=5 and revise all phase 5 sounds.
	Please follow the link below to access online reading books. Go to https://www.oxfordowl.co.uk Log in to find Goal. Then either listen to the story or read it yourself.		
Other	Today's subject focus will be Computing. Explore moving the turtle around the screen using https://www.j2e.com/jit5#turtle You can choose different backgrounds and turtle shapes. Can you make the turtle draw a square?		

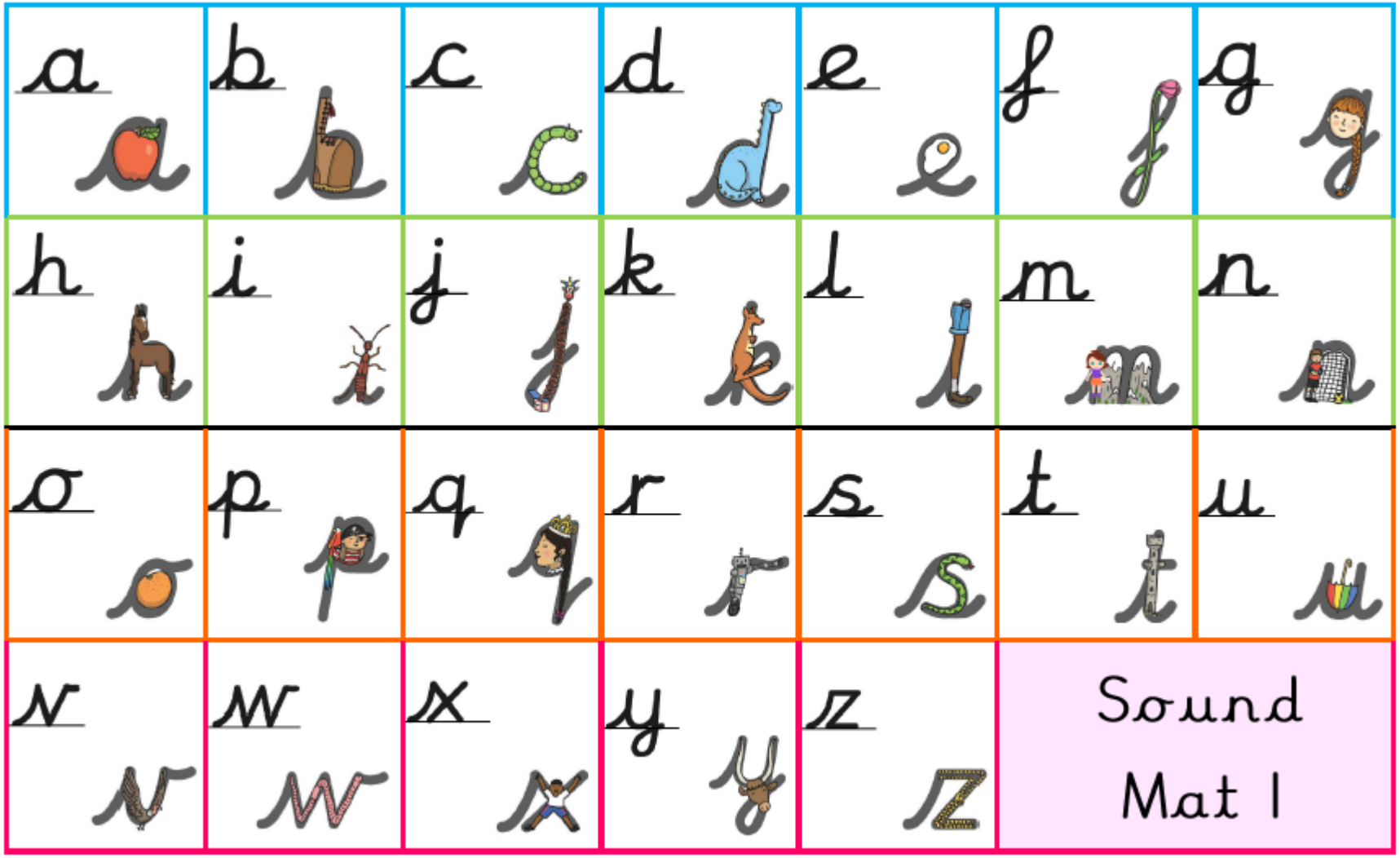
a b c d e f g
h i j k l m n
o p q r s t u
v w x y z
Sound
Mat 1

Sound Mat 2

ng	nk	sh	ch	th	ay	ai	ee	ea
igh	ow	oa	oo	oo	ar	or	ou	ow
oi	oy	er	ir	ur	air	ear	ure	qu

Challenge 2 and 3

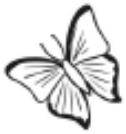

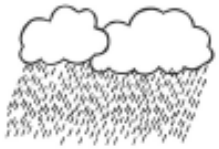

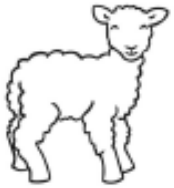

Write the spring words in alphabetical order.

lamb
chick
flower
butterfly
rain
showers
hatch
blossom

1. _____
2. _____
3. _____
4. _____
5. _____
6. _____
7. _____
8. _____

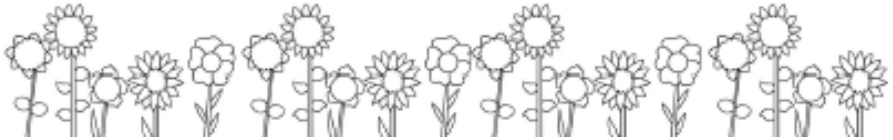

Can you order these words alphabetically and then write a sentence about them?

talon owlet mammal dark bird night

	_____
	_____
	_____
	_____
	_____
	_____

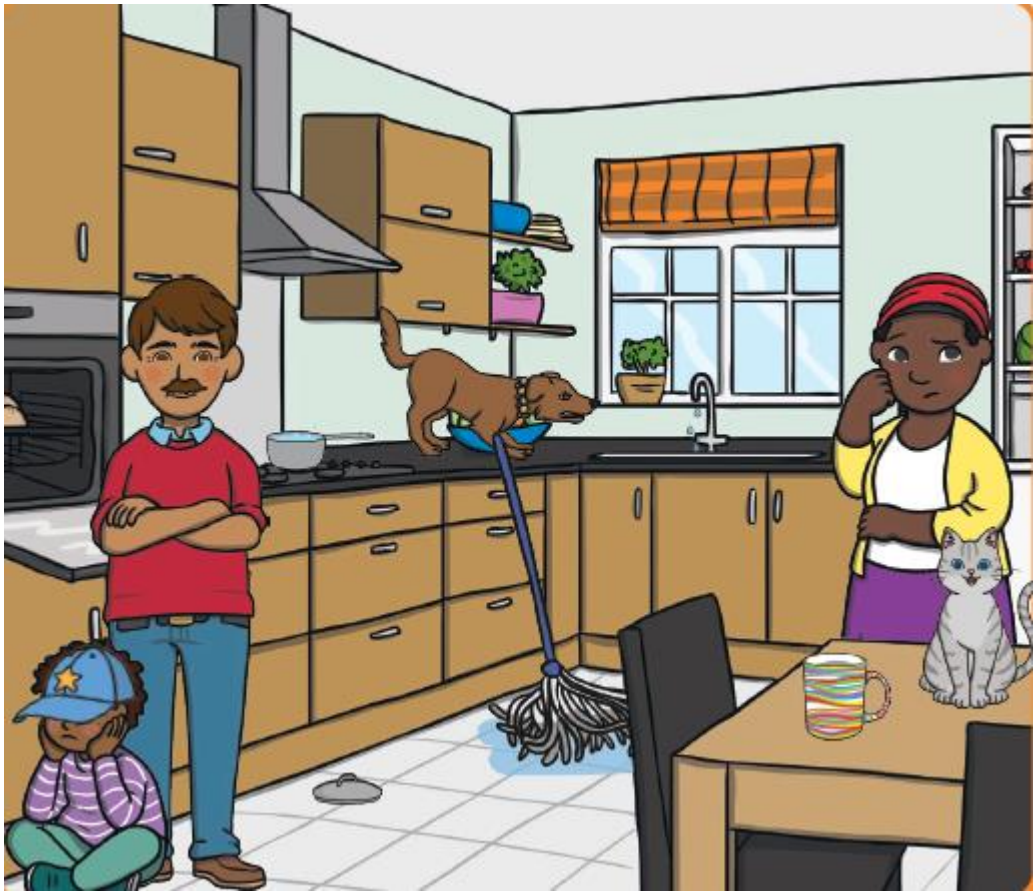

English Challenge 1:

Maths Challenge 1:
Use the grid below to help today ☺

1	2	3	4	5	6	7	8	9	10
11	12	13	14	15	16	17	18	19	20
21	22	23	24	25	26	27	28	29	30

1 List numbers from 2 to 8.

2						8

2 List numbers from 14 to 20.

14						20

3 List numbers from 17 to 23.

17						23

4 List numbers from 25 to 31.

25						31

Maths Challenge 2:
Use the grid below to help today ☺

1	2	3	4	5	6	7	8	9	10
11	12	13	14	15	16	17	18	19	20
21	22	23	24	25	26	27	28	29	30
31	32	33	34	35	36	37	38	39	40
41	42	43	44	45	46	47	48	49	50

Choose three numbers and order smallest to biggest. Can you order four numbers?

40	28	32
22	42	37
35	30	25
19	41	29

Can you order three numbers biggest to smallest?

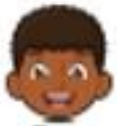

Maths Challenge 3:

Two children are counting.
Explain the mistakes made.

Dom

23, 24, 26, 27, 28

19, 20, 12, 22, 23

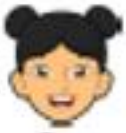

Tam

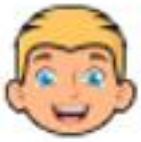

I have completed the number track correctly.

34	35	36	37	48	39	40	41	42

Is Jack correct?
If not, why? Explain how you know.